Can you put the symbols in?

$$\frac{1}{2} \quad > \quad = \quad < \quad \frac{1}{4}$$

Can you put the symbols in?

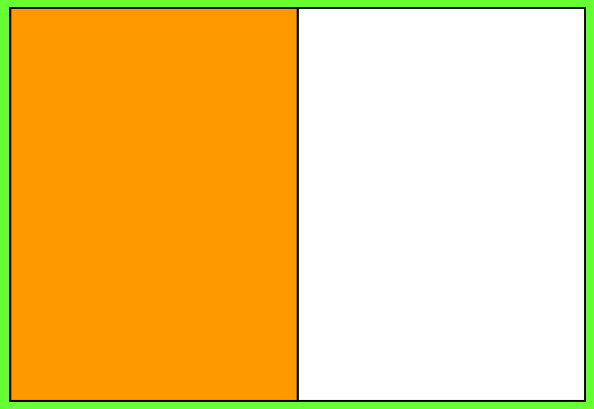

$$\frac{1}{2}$$

$>$

$=$

$<$

$$\frac{1}{4}$$

Can you put the symbols in?

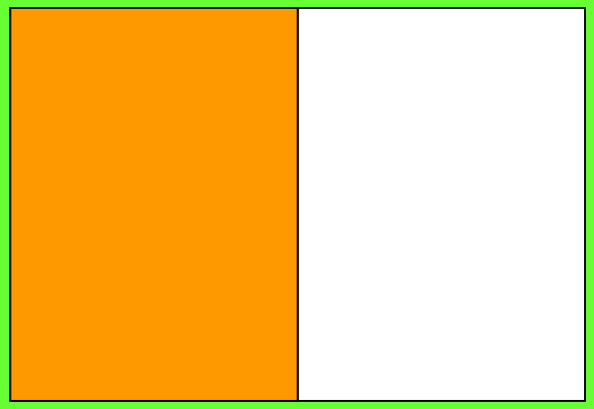

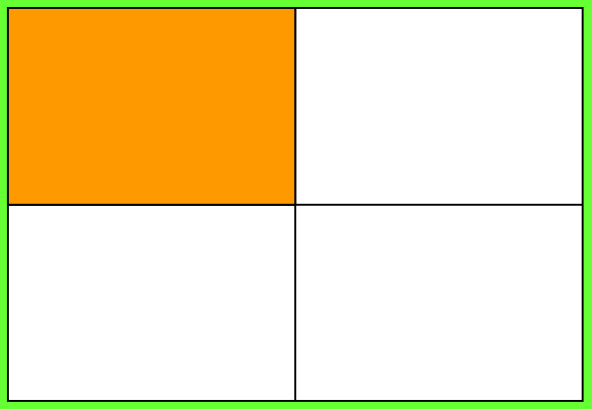

$$\frac{1}{2}$$

$>$

$=$

$<$

$$\frac{1}{4}$$

Can you put the symbols in?

$$\frac{1}{3}$$

$>$

$=$

$<$

$$\frac{1}{5}$$

Can you put the symbols in?

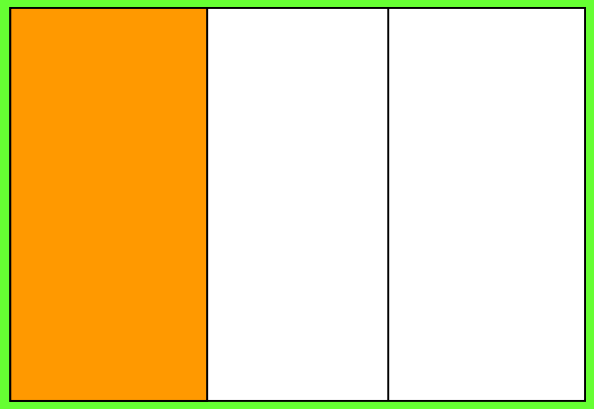

$$\frac{1}{3}$$

$>$

$=$

$<$

$$\frac{1}{5}$$

Can you put the symbols in?

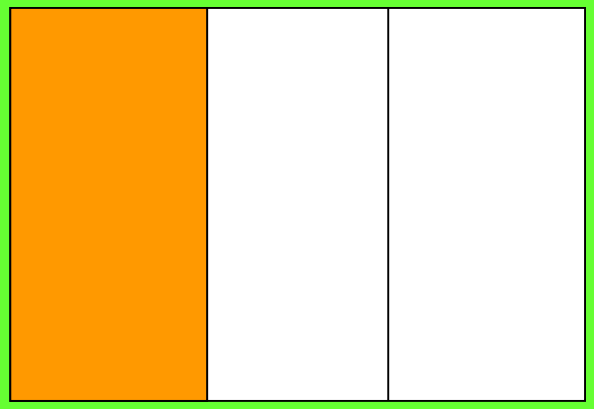

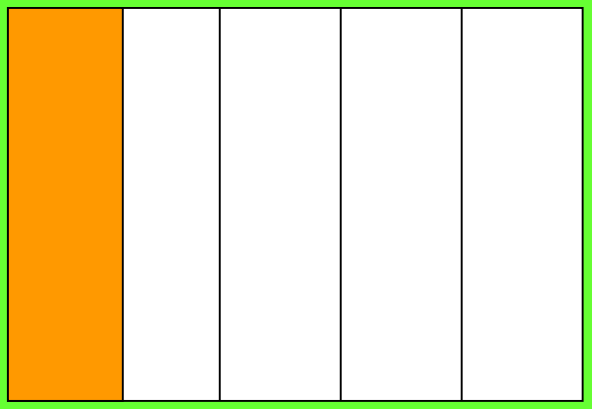

$$\frac{1}{3}$$

$>$

$=$

$<$

$$\frac{1}{5}$$

Can you put the symbols in?

$$\frac{3}{6}$$

$>$

$=$

$<$

$$\frac{8}{10}$$

Can you put the symbols in?

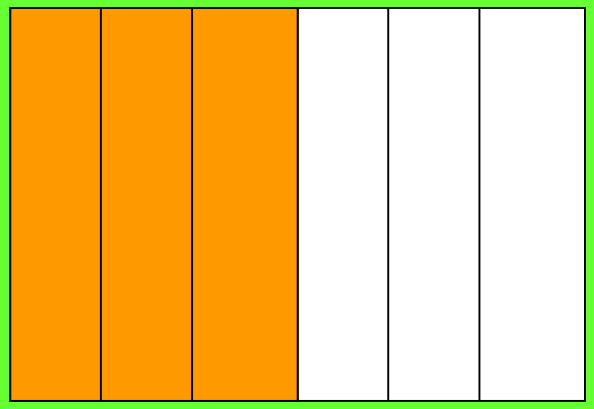

$$\frac{3}{6}$$

$>$

$=$

$<$

$$\frac{8}{10}$$

Can you put the symbols in?

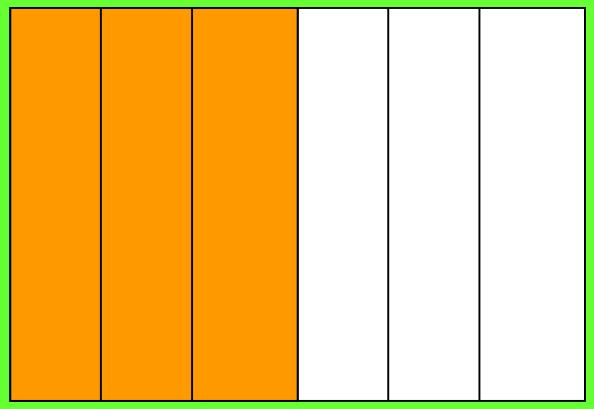

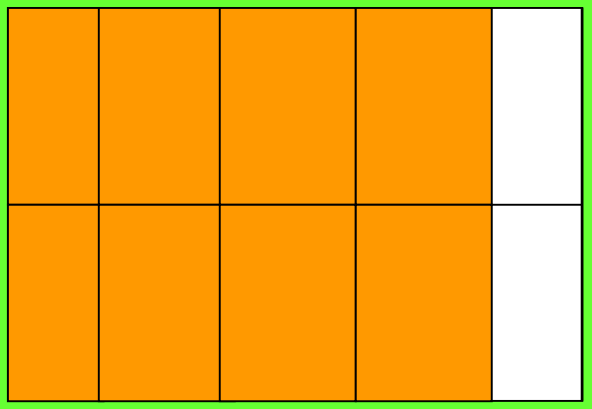

$$\frac{3}{6}$$

$>$

$=$

$<$

$$\frac{8}{10}$$

Can you put the symbols in?

$$\frac{3}{8}$$

$>$

$=$

$<$

$$\frac{1}{4}$$

Can you put the symbols in?

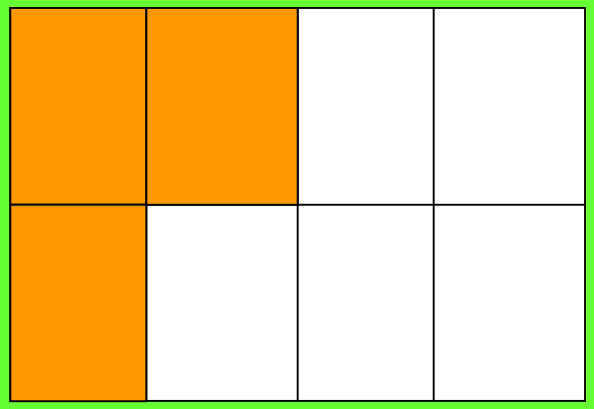

$$\frac{3}{8}$$

$>$

$=$

$<$

$$\frac{1}{4}$$

Can you put the symbols in?

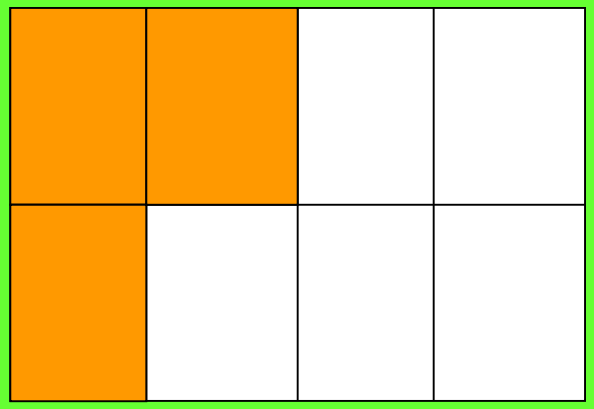

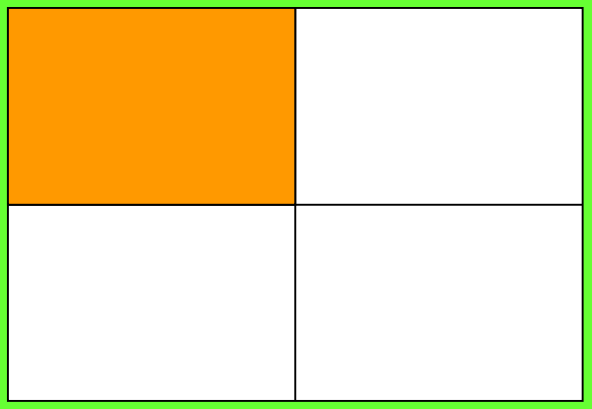

$$\frac{3}{8}$$

$>$

$=$

$<$

$$\frac{1}{4}$$

Can you put the symbols in?

$$\frac{6}{12}$$

$>$

$=$

$<$

$$\frac{3}{6}$$

Can you put the symbols in?

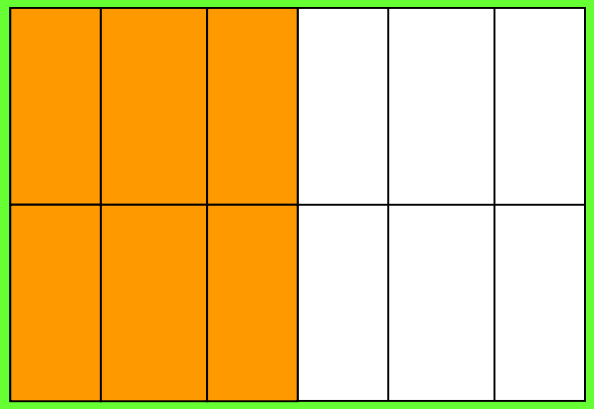

$$\frac{6}{12}$$

$>$

$=$

$<$

$$\frac{3}{6}$$

Can you put the symbols in?

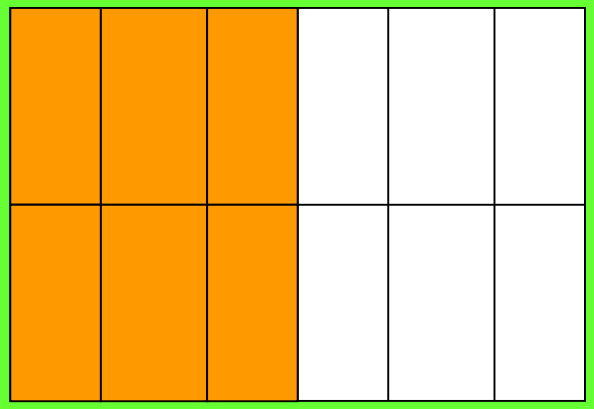

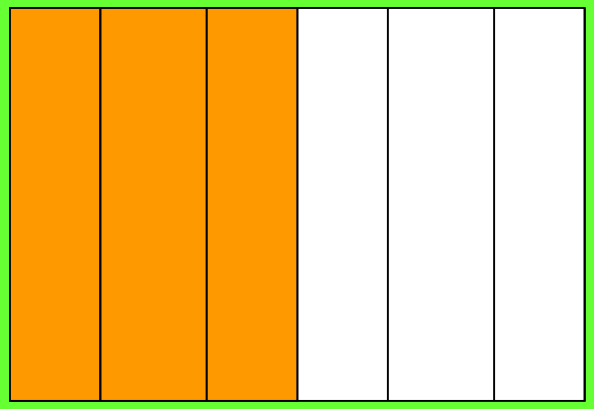

$$\frac{6}{12}$$

$>$

$=$

$<$

$$\frac{3}{6}$$

Well Done!