Compass Directions

I can use the eight compass points to describe routes on a map.

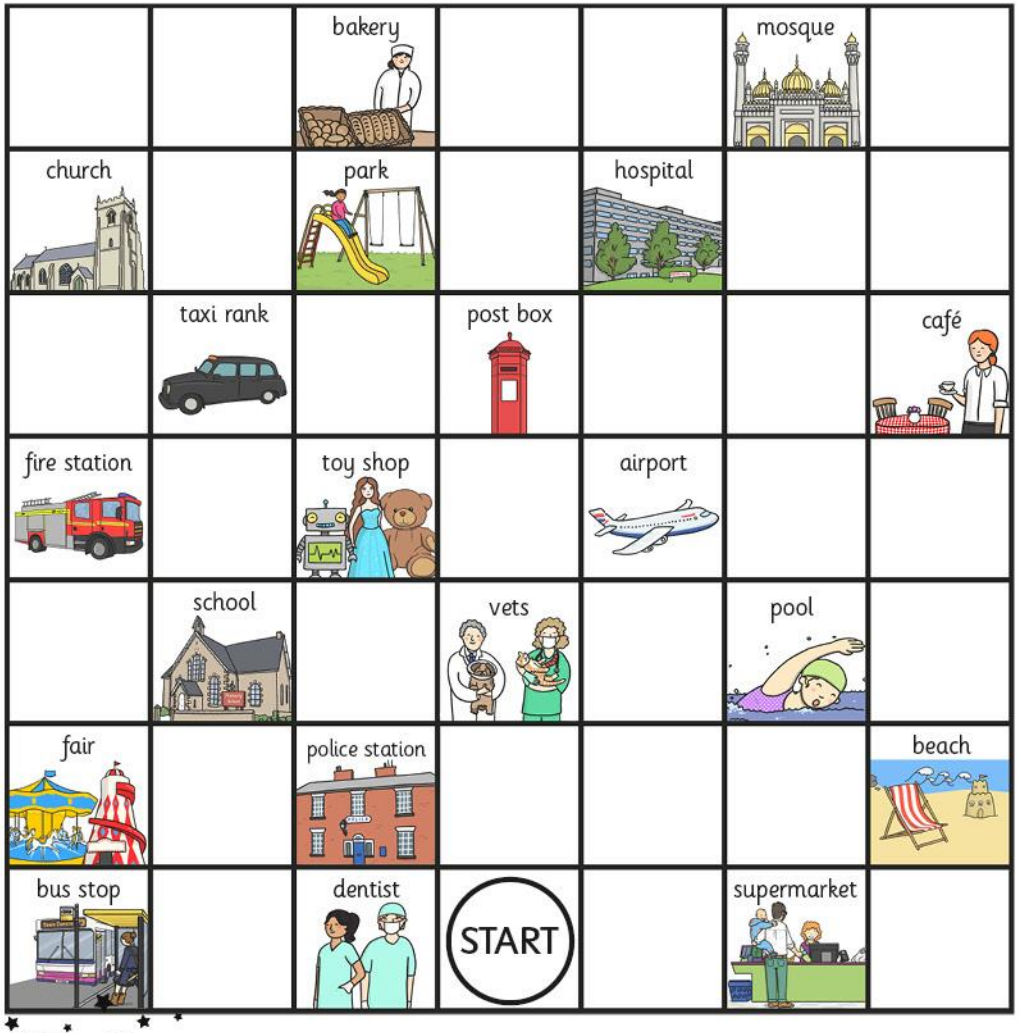

1. From the start go north 4 squares and west 2 squares. Where are you now?
2. From there, go north east 1 square and east 2 squares. Where are you now?
3. From there, go south 2 squares and south east 2 squares. Where are you now?
4. From there, go west 4 squares and south 1 square. Where are you now?
5. From there, go north west 1 square and west 1 square. Where are you now?
6. Start at the supermarket. How do you get to the church?
7. Direct someone from the pool to the park.
8.

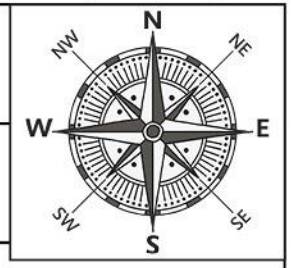

Write directions from somewhere on the map to another place.

Compass Directions - Answers

I can use the eight compass points to describe routes on a map.

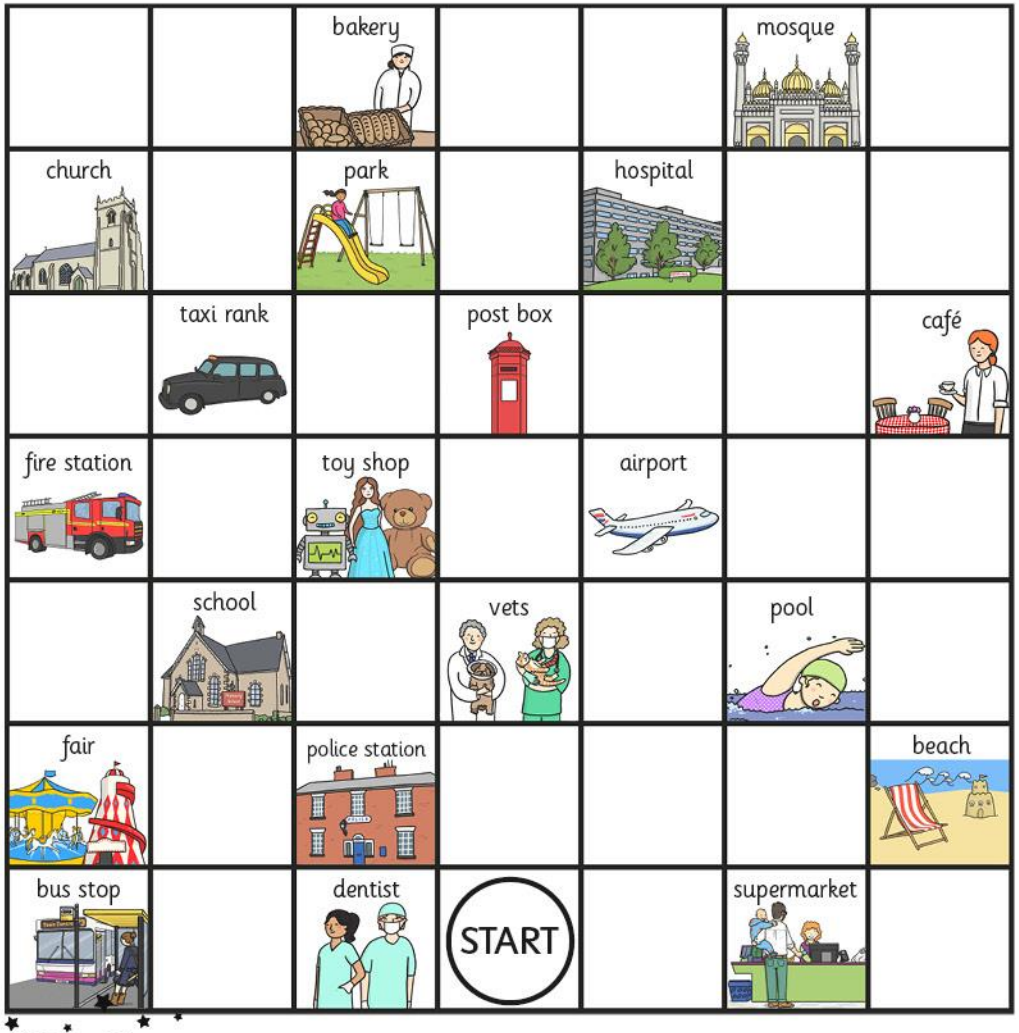

1. From the start go north 4 squares and west 2 squares. Where are you now?

   At the taxi rank.

2. From there, go north east 1 square and east 2 squares. Where are you now?

   At the hospital.

3. From there, go south 2 squares and south east 2 squares. Where are you now?

   At the beach.

4. From there, go west 4 squares and south 1 square. Where are you now?

   At the dentist.

5. From there, go north west 1 square and west 1 square. Where are you now?

   At the fair.

6. Start at the supermarket. How do you get to the church?

   5 squares north west.

7. Direct someone from the pool to the park.

   3 squares north west.

8. Write directions from somewhere on the map to another place.

   Each child's answer will differ.

twinkl planit
visit twinkl.com