Ordering numbers

1 **a)** What numbers are shown?

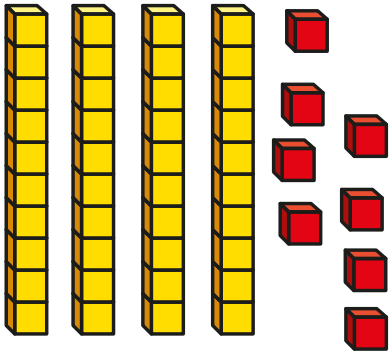

48

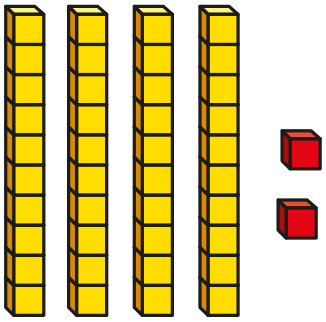

42

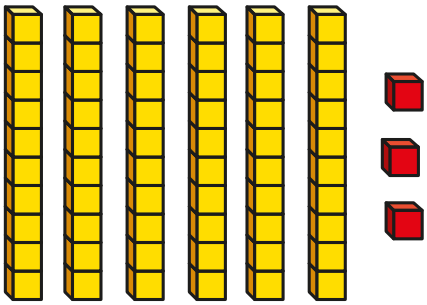

63

b) Write the numbers in order.
Start with the smallest.

42	48	63
smallest		greatest

2 Three hens lay these eggs.

Hen 1	Hen 2	Hen 3
10 eggs 10 eggs 10 eggs	10 eggs 10 eggs	10 eggs 10 eggs 10 eggs 10 eggs 10 eggs

Put the number of eggs in order.
Start with the greatest number.

53	30	19
greatest		smallest

3

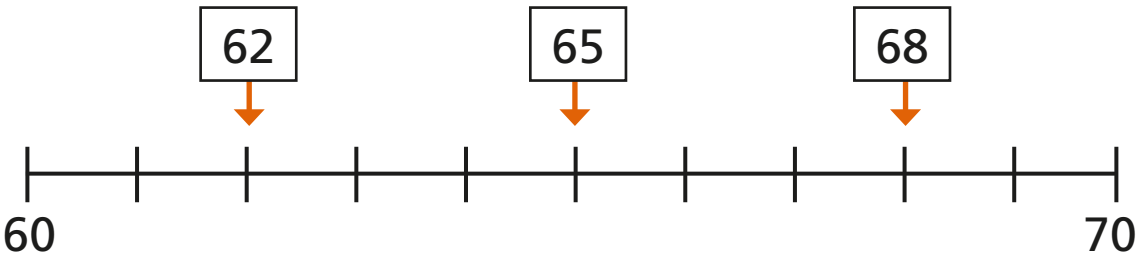

Three numbers are labelled on a number line.

Write the numbers in order.
Start with the smallest number.

62	65	68
smallest		greatest

4 Put the numbers in order.
Start with the smallest number.

a) 53, 58, 47 — 47, 53, 58

b) 19, 83, 7 — 7, 19, 83

5 Tick all the numbers between 80 and 100

72 **95** ✓ **11** **85** ✓ **9**

© White Rose Maths 2020