Compare volume

1

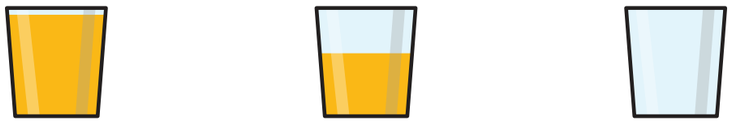

Here are three glasses.

A B C

a) Which glass is empty? C

b) Which glass is half full? B

c) Which glass is full? A

2 Tommy has some milk in a glass. 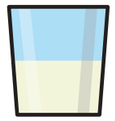

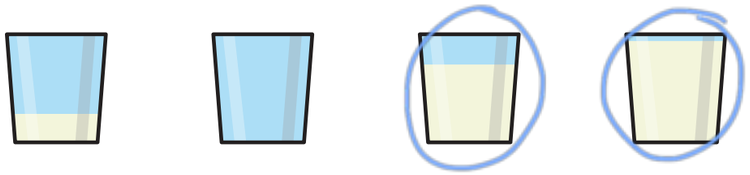

Circle all the glasses that have more milk than Tommy's.

3 Eva, Ron and Amir have some juice.

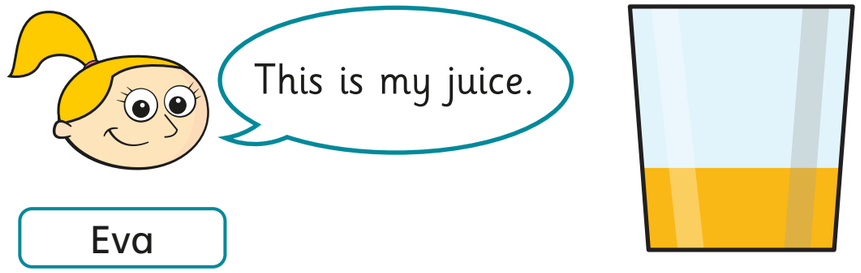

Shade the glasses to show how much juice Ron and Amir could have.

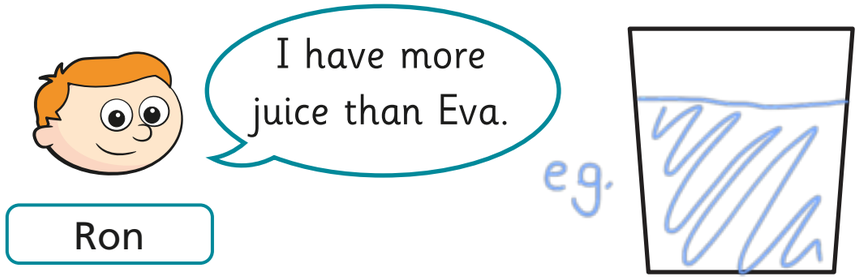

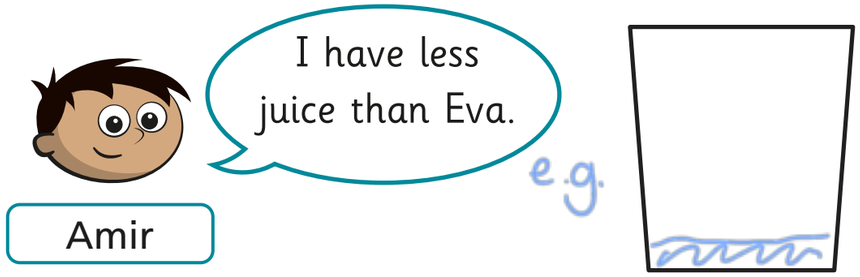

Compare answers with a partner.

© White Rose Maths 2020

4

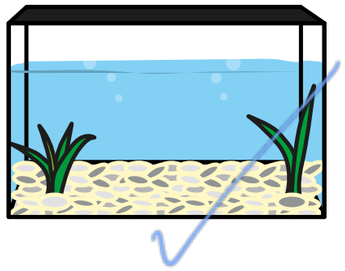

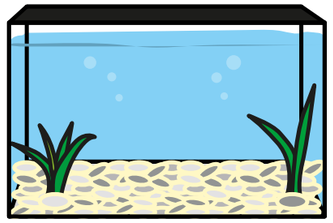

Which fish tank contains less water?

Tick your answer.

5

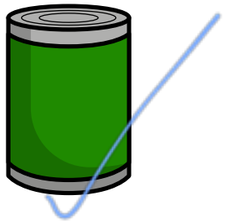

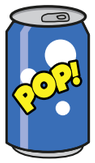

Tick the object with the greater capacity.

6

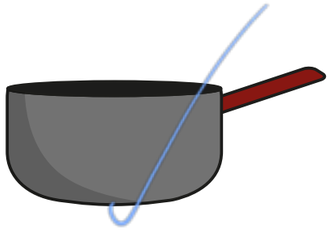

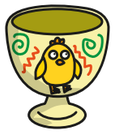

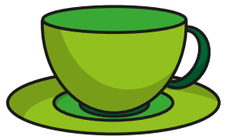

Tick the object with the greatest capacity.

7 Put these objects in order of how much water they can hold.

Start with the object that has the smallest capacity.

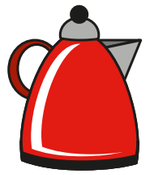

A

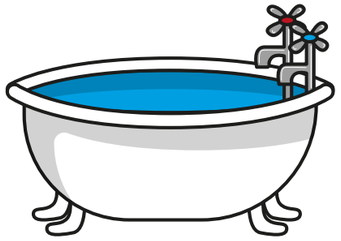

B

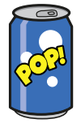

C

C A B

smallest greatest

8 Whitney says B contains more water than A.

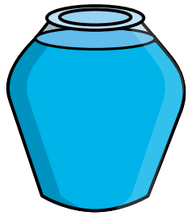

A

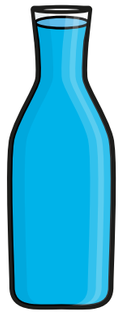

B

Why might Whitney think this?

What could she do to check?

© White Rose Maths 2020