Subtract two 4-digit numbers – no exchange

1 Use the place value chart to work out 5,624 – 2,301

Th	H	T	O
1,000 1,000 1,000 1,000 1,000	100 100 100 100 100 100	10 10	1 1 1 1

5,624 – 2,301 = ☐

Complete the calculation.

		Th	H	T	O	
		5	6	2	4	
	–	2	3	0	1	

What is the same about the representations?

What is different?

2 Use the place value charts to complete the calculations.

a) 3,412 – 1,201

Th	H	T	O
1,000 1,000 1,000	100 100 100 100	10	1 1

		Th	H	T	O	
		3	4	1	2	
	–	1	2	0	1	

b) 5,361 – 3,241

Th	H	T	O
1,000 1,000 1,000 1,000 1,000	100 100 100	10 10 10 10 10 10	1

		Th	H	T	O	
		5	3	6	1	
	–	3	2	4	1	

c) 7,405 – 404

Th	H	T	O
1,000 1,000 1,000 1,000 1,000 1,000 1,000	100 100 100 100		1 1 1 1 1

		Th	H	T	O	
		7	4	0	5	
	–		4	0	4	

3 Complete the calculations.

a)

		Th	H	T	O	
		9	3	1	6	
	–	7	2	0	5	

b)

		Th	H	T	O	
		8	0	6	1	
	–	3	0	6	0	

c)

		Th	H	T	O	
		4	9	2	7	
	–		3	1	5	

© White Rose Maths 2019

4 Aisha is calculating 7,585 – 316

		Th	H	T	O	
		7	5	8	5	
	–	3	1	6		
		4	4	2	5	

7,585 – 316 = 4,425

Do you agree with Aisha? _____

Explain your answer.

5 Complete the calculations. Show your workings.

a) 6,205 – 104 = ☐

b) 3,749 – 1,642 = ☐

c) ☐ = 5,371 – 3,260

d) ☐ = 9,853 – 853

6

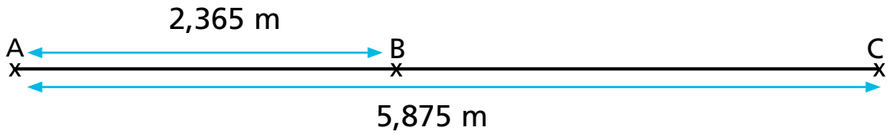

The distance from A to B is 2,365 m.

The distance from A to C is 5,875 m in the same direction.

How far is C from B?

☐

7 Whitney and Ron are playing a game.

Whitney has 1,353 points.

Ron has 230 points fewer than Whitney.

How many points do they have altogether?

☐

© White Rose Maths 2019