Multiply unit fractions by an integer

1 Complete the calculations.

Use the bar models to help you.

a)

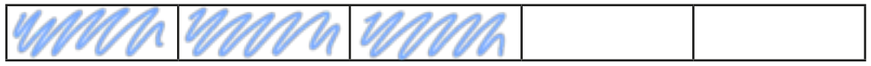

$\frac{1}{5} + \frac{1}{5} + \frac{1}{5} = \boxed{\frac{3}{5}}$ $\qquad$ $3 \times \frac{1}{5} = \boxed{\frac{3}{5}}$

b)

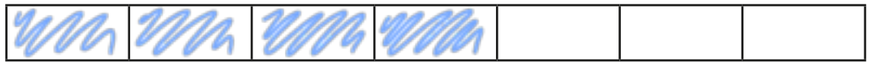

$\frac{1}{7} + \frac{1}{7} + \frac{1}{7} + \frac{1}{7} = \boxed{\frac{4}{7}}$ $\qquad$ $4 \times \frac{1}{7} = \boxed{\frac{4}{7}}$

c)

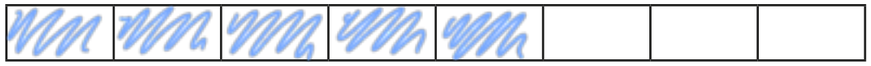

$\frac{1}{8} + \frac{1}{8} + \frac{1}{8} + \frac{1}{8} + \frac{1}{8} = \boxed{\frac{5}{8}}$ $\qquad$ $5 \times \frac{1}{8} = \boxed{\frac{5}{8}}$

d)

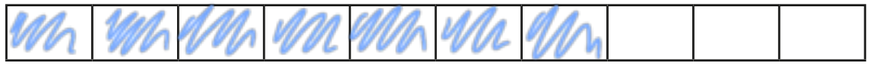

$\frac{1}{10} + \frac{1}{10} + \frac{1}{10} + \frac{1}{10} + \frac{1}{10} + \frac{1}{10} + \frac{1}{10} = \boxed{\frac{7}{10}}$ $\qquad$ $7 \times \frac{1}{10} = \boxed{\frac{7}{10}}$

2 Complete the multiplications.

a) $3 \times \frac{1}{8} = \boxed{\frac{3}{8}}$

b) $3 \times \frac{1}{10} = \boxed{\frac{3}{10}}$

c) $\frac{1}{8} \times 5 = \boxed{\frac{5}{8}}$

d) $9 \times \frac{1}{10} = \boxed{\frac{9}{10}}$

e) $\frac{1}{5} \times 4 = \boxed{\frac{4}{5}}$

f) $\frac{1}{9} \times 8 = \boxed{\frac{8}{9}}$

g) $8 \times \frac{1}{11} = \boxed{\frac{8}{11}}$

h) $\frac{1}{11} \times 10 = \boxed{\frac{10}{11}}$

3 Match the addition to the equivalent multiplication.

$\frac{1}{3} + \frac{1}{3}$	$2 \times \frac{1}{5}$
$\frac{1}{5} + \frac{1}{5} + \frac{1}{5}$	$\frac{1}{4} \times 3$
$\frac{1}{5} + \frac{1}{5}$	$3 \times \frac{1}{5}$
$\frac{1}{4} + \frac{1}{4} + \frac{1}{4}$	$2 \times \frac{1}{3}$

© White Rose Maths 2019

4 A pizza is cut into sixths.

Jack eats five of the slices.

Write a multiplication to represent this.

$\boxed{5} \times \boxed{\frac{1}{6}} = \boxed{\frac{5}{6}}$

5 Complete the multiplications.

Use the number lines to help you.

Give each answer as an improper fraction and as a mixed number.

a)

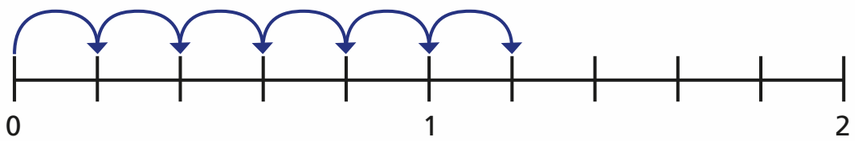

$6 \times \frac{1}{5} = \boxed{\frac{6}{5}} = \boxed{1\frac{1}{5}}$

b)

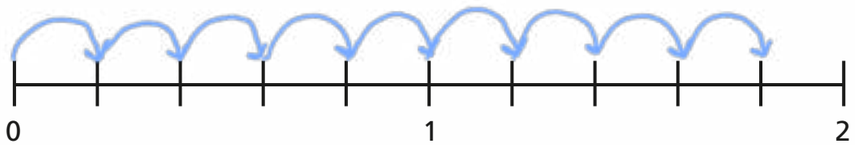

$9 \times \frac{1}{5} = \boxed{\frac{9}{5}} = \boxed{1\frac{4}{5}}$

6 Complete the multiplications.

a) $11 \times \frac{1}{10} = \boxed{\frac{11}{10}} = \boxed{1\frac{1}{10}}$

b) $11 \times \frac{1}{9} = \boxed{\frac{11}{9}} = \boxed{1\frac{2}{9}}$

c) $\frac{1}{8} \times 11 = \boxed{\frac{11}{8}} = \boxed{1\frac{3}{8}}$

d) $11 \times \frac{1}{7} = \boxed{\frac{11}{7}} = \boxed{1\frac{4}{7}}$

e) $11 \times \frac{1}{6} = \boxed{\frac{11}{6}} = \boxed{1\frac{5}{6}}$

What do you notice?

Does this pattern continue?

7 Complete the calculations.

a) $\boxed{2} \times \frac{1}{3} = \frac{2}{3}$

b) $\boxed{3} \times \frac{1}{3} = 1$

c) $\boxed{7} \times \frac{1}{7} = 1$

d) $\frac{1}{7} \times \boxed{10} = 1\frac{3}{7}$

e) $\frac{1}{8} \times \boxed{11} = 1\frac{3}{8}$

f) $\boxed{7} \times \frac{1}{2} = 3\frac{1}{2}$

g) $\boxed{10} \times \frac{1}{3} = 3\frac{1}{3}$

h) $\frac{1}{4} \times \boxed{13} = 3\frac{1}{4}$

© White Rose Maths 2019

Multiply non-unit fractions by an integer

1 Complete the calculations.

Use the bar models to help you.

a)

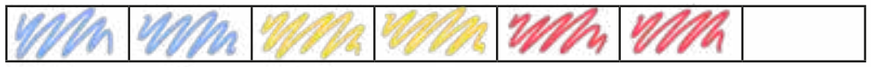

$\frac{2}{7} + \frac{2}{7} + \frac{2}{7} = \frac{6}{7}$

$3 \times \frac{2}{7} = \frac{6}{7}$

b)

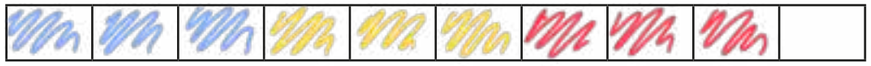

$\frac{3}{10} + \frac{3}{10} + \frac{3}{10} = \frac{9}{10}$

$3 \times \frac{3}{10} = \frac{9}{10}$

c)

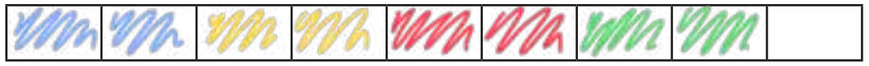

$\frac{2}{9} + \frac{2}{9} + \frac{2}{9} + \frac{2}{9} = \frac{8}{9}$

$4 \times \frac{2}{9} = \frac{8}{9}$

d)

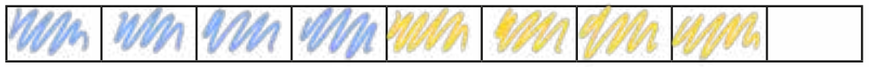

$\frac{4}{9} + \frac{4}{9} = \frac{8}{9}$

$2 \times \frac{4}{9} = \frac{8}{9}$

What do you notice about parts c) and d)? Talk to a partner.

2 Complete the multiplications.

a) $2 \times \frac{3}{7} = \frac{6}{7}$

b) $3 \times \frac{3}{11} = \frac{9}{11}$

c) $\frac{2}{11} \times 4 = \frac{8}{11}$

d) $5 \times \frac{2}{11} = \frac{10}{11}$

e) $\frac{2}{15} \times 7 = \frac{14}{15}$

f) $\frac{7}{15} \times 2 = \frac{14}{15}$

3

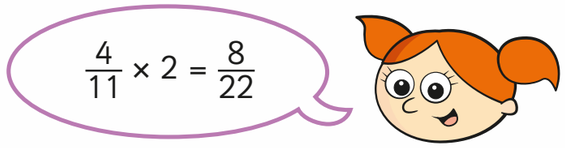

Explain the mistake that Alex has made.

She has multiplied both the numerator and the denominator.

$\frac{4}{11} \times 2 = \frac{8}{11}$

4

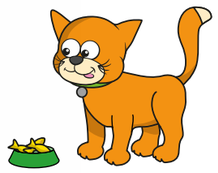

A cat eats $\frac{2}{15}$ of a bag of biscuits a day.

What fraction of the bag does the cat eat in 4 days?

The cat eats $\frac{8}{15}$ of the bag in 4 days.

© White Rose Maths 2019

5 Complete the multiplications.

Use the number lines to help you.

Give each answer as an improper fraction and as a mixed number.

a)

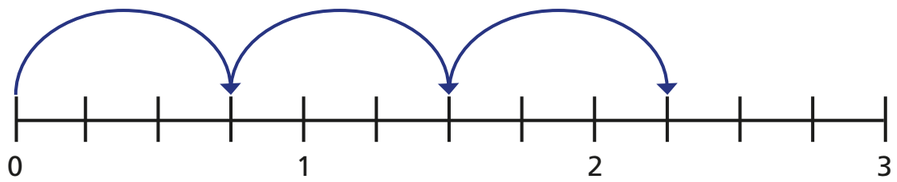

$3 \times \frac{3}{4} = \boxed{\frac{9}{4}} = \boxed{2\frac{1}{4}}$

b)

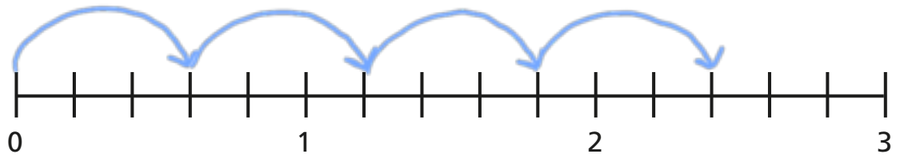

$4 \times \frac{3}{5} = \boxed{\frac{12}{5}} = \boxed{2\frac{2}{5}}$

c)

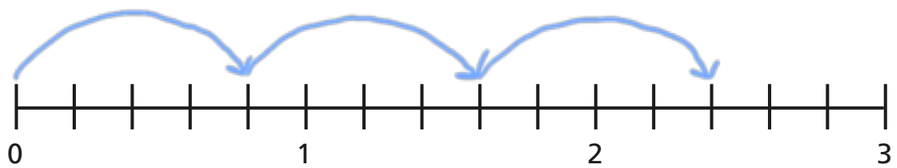

$3 \times \frac{4}{5} = \boxed{\frac{12}{5}} = \boxed{2\frac{2}{5}}$

6 Complete the multiplications.

a) $5 \times \frac{2}{3} = \boxed{\frac{10}{3}} = \boxed{3\frac{1}{3}}$

b) $4 \times \frac{4}{5} = \boxed{\frac{16}{5}} = \boxed{3\frac{1}{5}}$

c) $\frac{2}{7} \times 11 = \boxed{\frac{22}{7}} = \boxed{3\frac{1}{7}}$

d) $4 \times \frac{7}{9} = \boxed{\frac{28}{9}} = \boxed{3\frac{1}{9}}$

e) $17 \times \frac{2}{11} = \boxed{\frac{34}{11}} = \boxed{3\frac{1}{11}}$

f) Describe the pattern you can see in the answers.

g) What could the next multiplication in the pattern be?

Write two possible options.

e.g. $\frac{5}{13} \times 8$

$10 \times \frac{4}{13}$

7 Here are some digit cards.

1	3	5	7

Use the digit cards to complete the multiplication.

$\boxed{5} \times \frac{\boxed{3}}{8} = \frac{15}{8} = \boxed{1}\frac{\boxed{7}}{8}$

© White Rose Maths 2019