Telling time to 5 minutes

1 Complete the table.

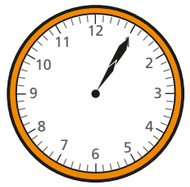	5 past 1
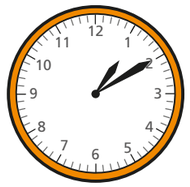	10 past 1
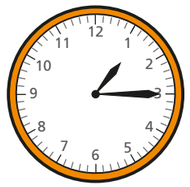	quarter past 1
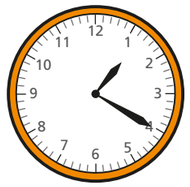	20 past 1
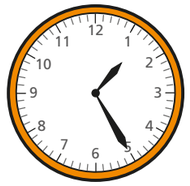	25 past 1
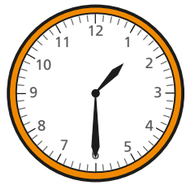	half past 1

2 Complete the table.

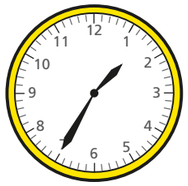	25 to 2
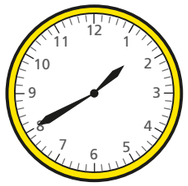	20 to 2
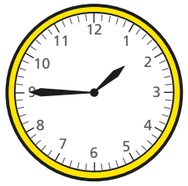	quarter to 2
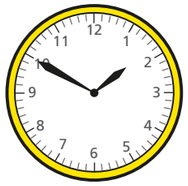	10 to 2
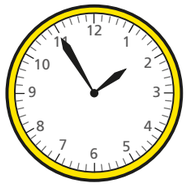	5 to 2
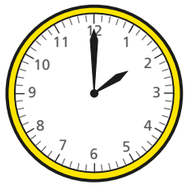	2 o'clock

© White Rose Maths 2020

3 Write the time shown on each clock.

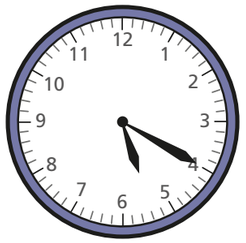

20 past 5

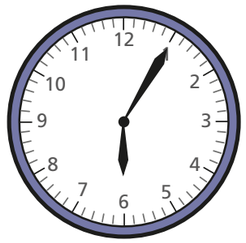

5 past 6

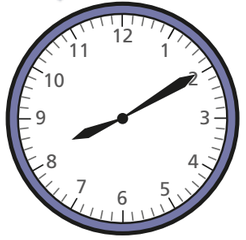

10 past 8

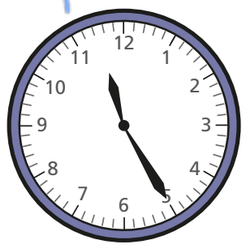

25 past 11

4 Write the time shown on each clock.

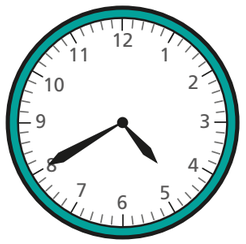

20 to 5

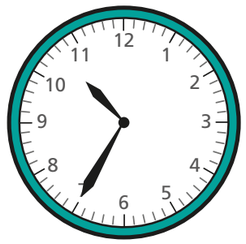

25 to 11

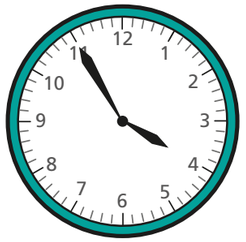

5 to 4

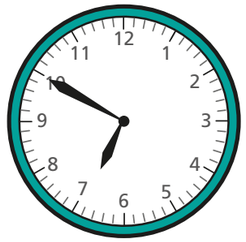

10 to 7

5 Jack and Mo read the time on the clock.

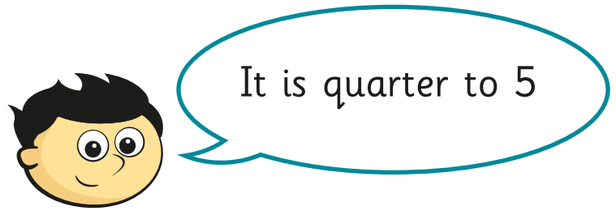

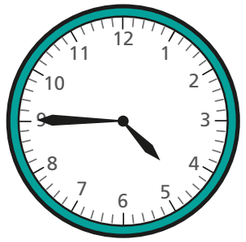

Jack

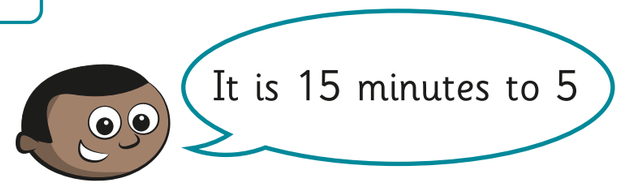

Mo

Who is correct? Both

How do you know?

6

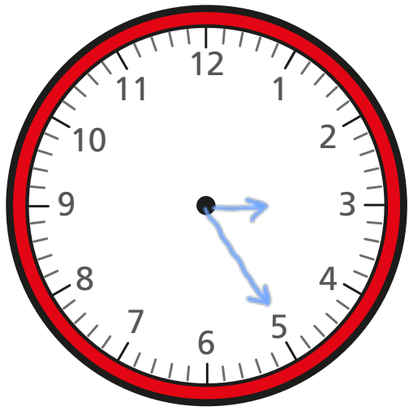

Draw on the clock to show 25 minutes past 3

© White Rose Maths 2020