Time to the hour

1

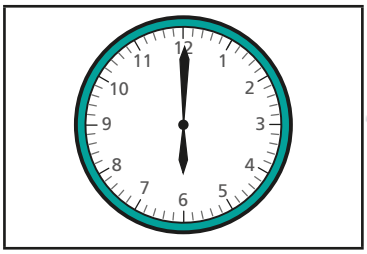

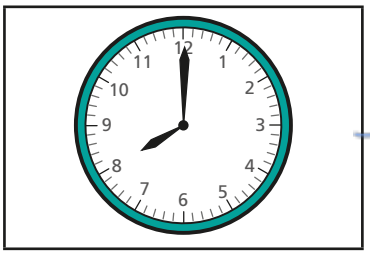

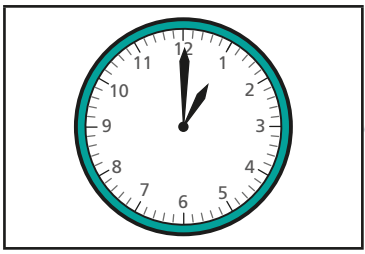

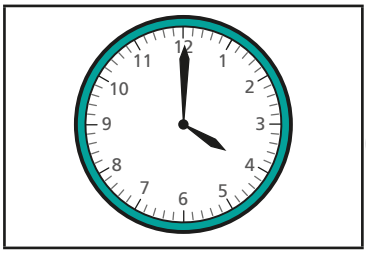

Match the clocks to the times.

8 o'clock

6 o'clock

4 o'clock

1 o'clock

2 Complete the pattern.

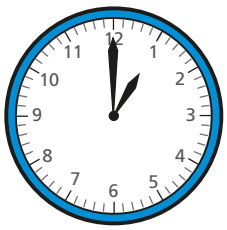

1 o'clock

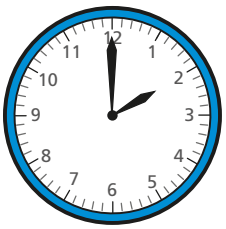

2 o'clock

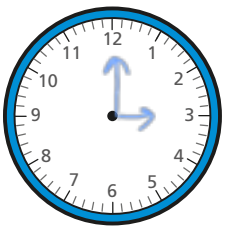

3 o'clock

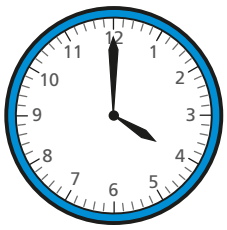

4 o'clock

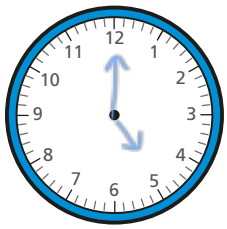

5 o'clock

What time comes next?

3 Tick the time that matches the clock.

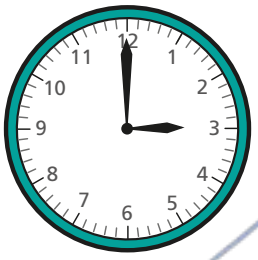

3 o'clock

12 o'clock

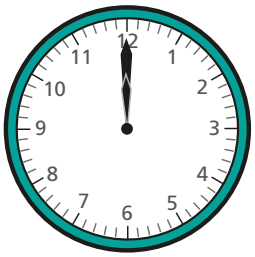

3 o'clock

12 o'clock

4 Tick the time that is more likely.

a) Mo goes to school.

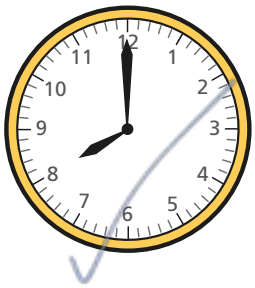

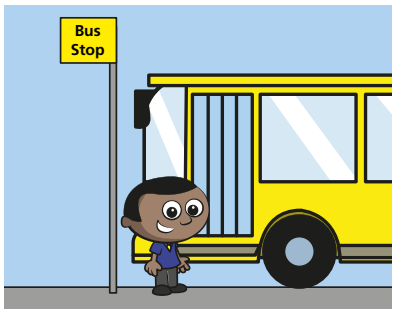

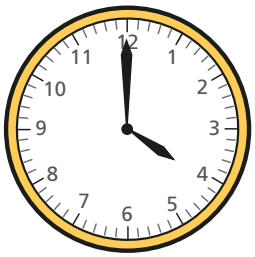

b) Mo goes to bed.

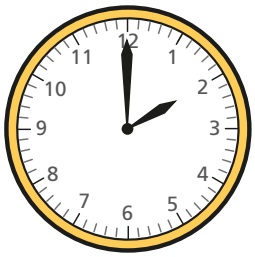

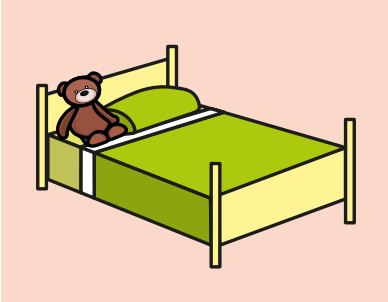

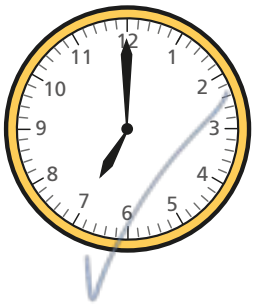

c) Mo has lunch.

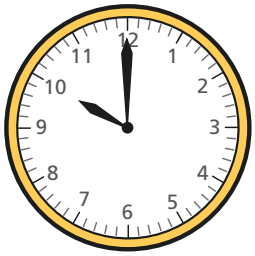

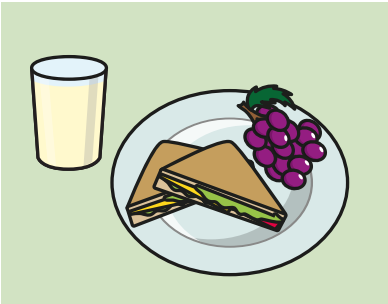

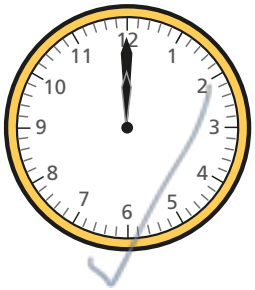

© White Rose Maths 2020