O’clock and half past

1

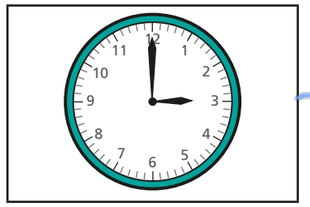

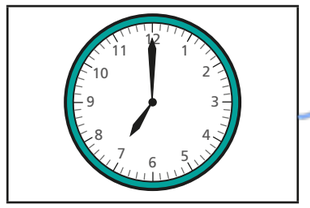

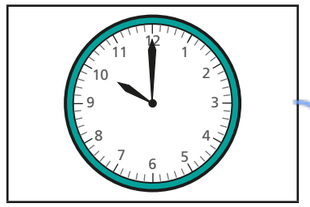

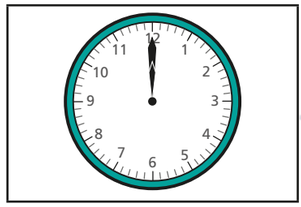

Match the clocks to the times.

7 o’clock

3 o’clock

12 o’clock

10 o’clock

Complete the sentence.

At o’clock, the minute hand points to 12

2

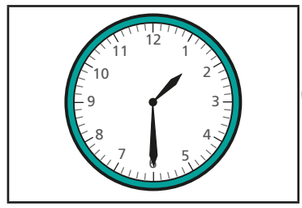

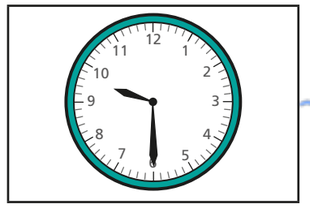

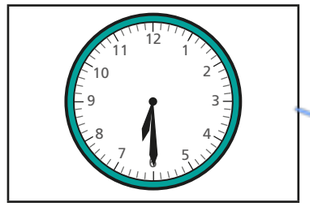

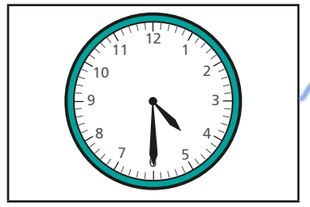

Match the clocks to the times.

half past 4

half past 1

half past 9

half past 6

Complete the sentence.

At half past, the minute hand points to 6

© White Rose Maths 2020

3 Write the time shown on each clock.

Use the word bank to help you.

o'clock | half past

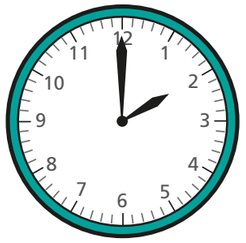

2 o'clock

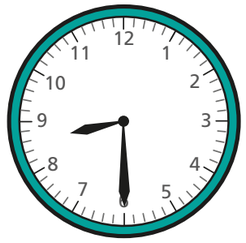

half past 8

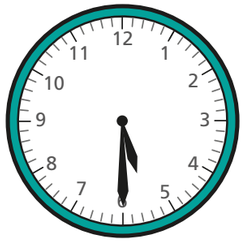

half past 5

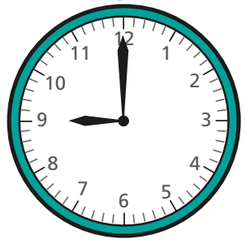

9 o'clock

4 Draw hands to show the time on each clock.

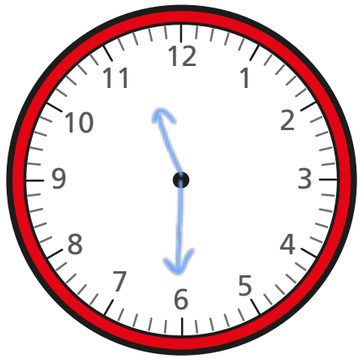

half past 11

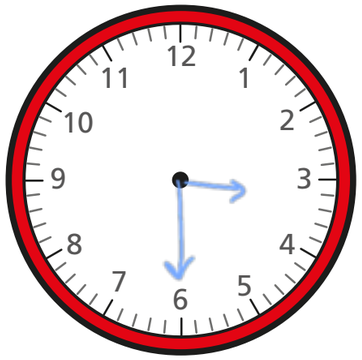

half past 3

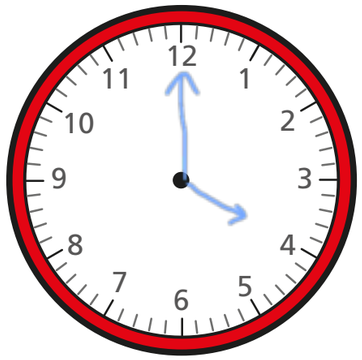

4 o'clock

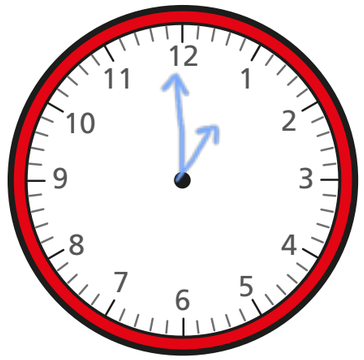

1 o'clock

5 Circle to show whether each sentence is true or false.

a)

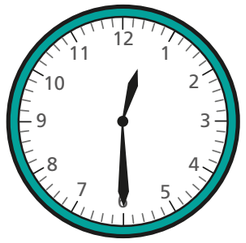

The clock shows 6 o'clock.

true **false**

b)

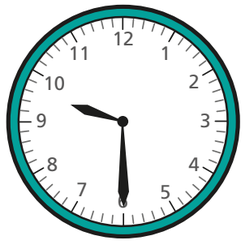

The clock shows half past 10

true **false**

c)

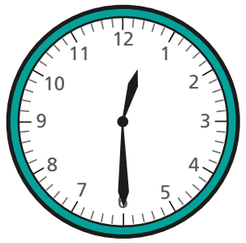

The clock shows half past 12

true **false**

Compare answers with a partner.

© White Rose Maths 2020