Compare durations of time

1 Write <, > or = to compare the durations of time.

a) 50 minutes ◯ 1 hour

b) quarter of an hour ◯ 15 minutes

c) half an hour ◯ 25 minutes

2 Write the times in order from shortest to longest.

90 minutes | one hour | 45 minutes

shortest _____

_____

longest _____

3

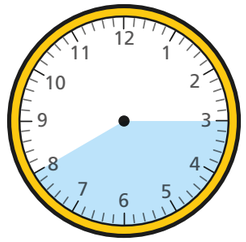

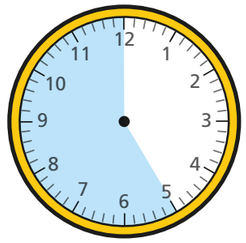

Circle all the durations of time that are longer than half an hour.

35 minutes

three-quarters of an hour

4 Circle all the durations of time that are shorter than half an hour.

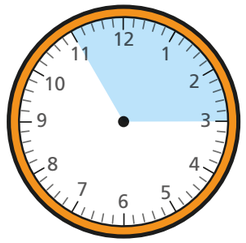

25 minutes

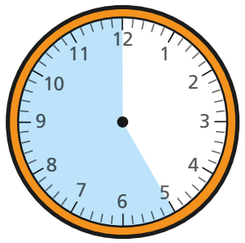

three-quarters of an hour

© White Rose Maths 2020

5

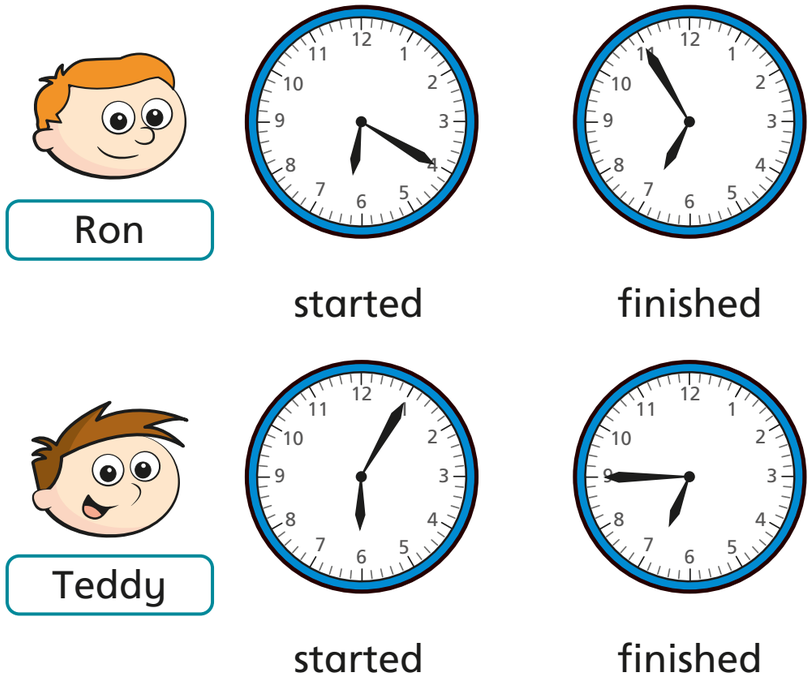

The clocks show the times that Ron and Teddy started and finished tidying their rooms.

Who tidied their room in the shortest amount of time? _____

How did you work this out?

6

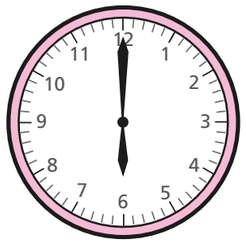

Aisha and Kim both started their homework at 6 o'clock.

Aisha finished her homework at 25 past 6

Kim's homework took her 10 minutes longer.

What time did Kim finish her homework?

_____

7 The children in Class 2 ran around the edge of the school field.

The table shows their start and finish times.

Name	Start time	Finish time
Tommy	10 past 2	half past 2
Amir	quarter past 2	half past 2
Dora	20 past 2	quarter to 3
Rosie	20 past 2	20 to 3

Use the information in the table to complete the sentences.

a) _____ took the longest time.

b) _____ took the shortest time.

c) Tommy ran faster than _____.

d)

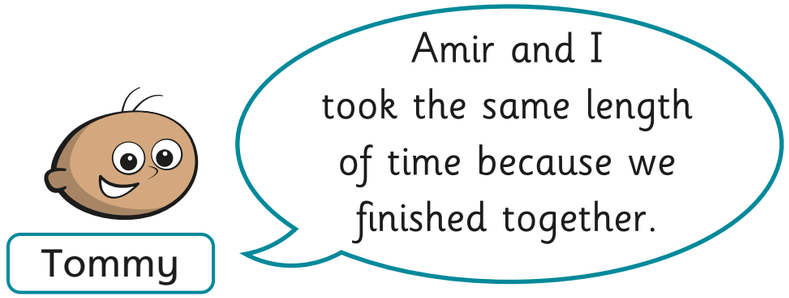

Is Tommy correct? _____

How do you know?

© White Rose Maths 2020