# Regular and irregular polygons

**1** Measure and label the sides and angles of each shape.

**a)**

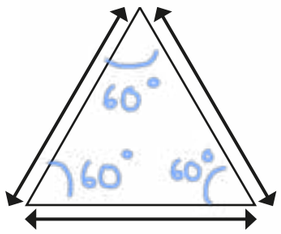


Side lengths depend on how the sheets are printed.

**b)**

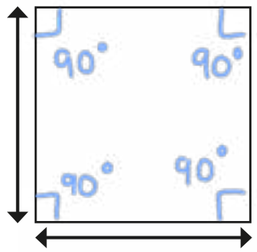


**c)**

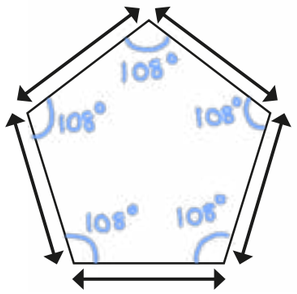


What do you notice about your answers?

These are all examples of regular polygons.

Explain in your own words what a regular polygon is.

**2** Measure and label the sides and angles of each shape.

**a)**

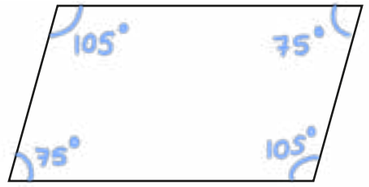


**b)**

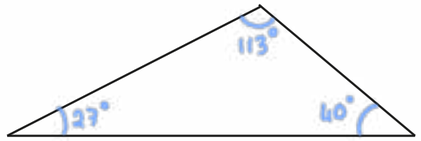


**c)**

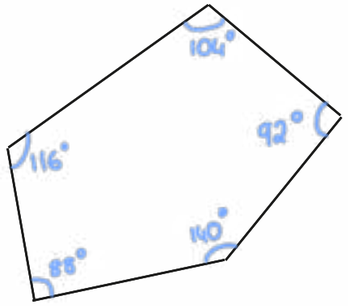


What do you notice about your answers?

These are all examples of irregular polygons.

Explain in your own words what an irregular polygon is.

A polygon where the sides and angles are not all equal.

© White Rose Maths 2020

**3** One polygon in each set is regular. Tick the regular polygon.

**a)**

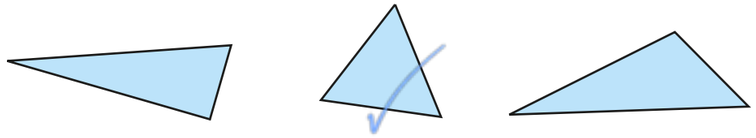

**b)**

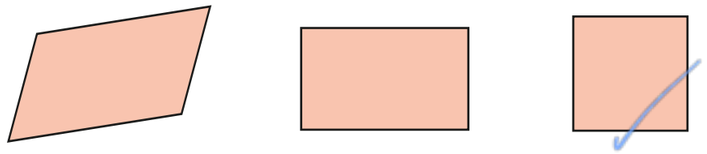

**c)**

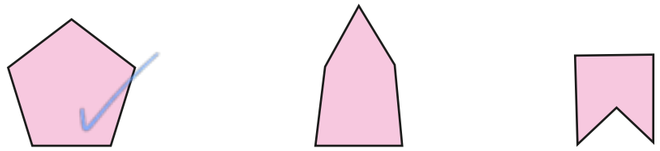

**d)**

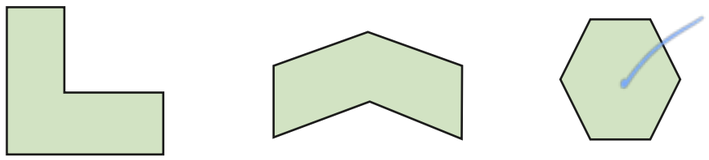

How did you know which one was regular without measuring?

**4** Draw two regular and two irregular polygons on the grid.

e.g.

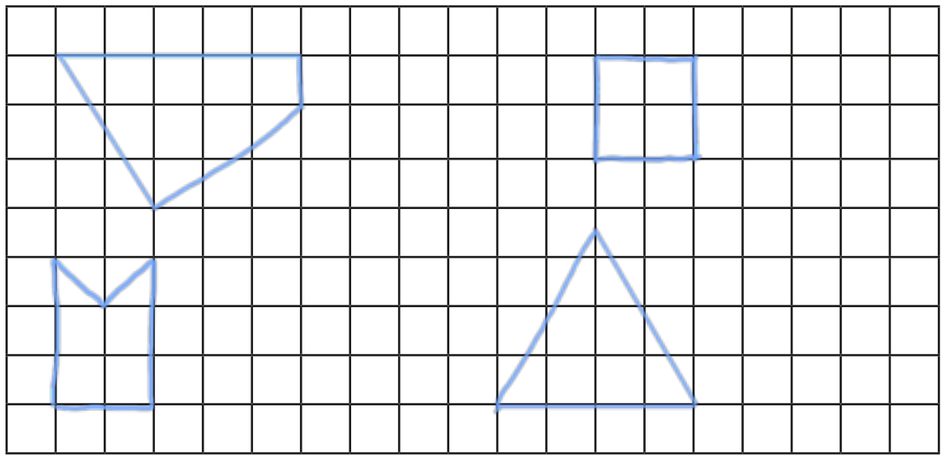

Compare your polygons with a partner.

What is the same and what is different?

**5**

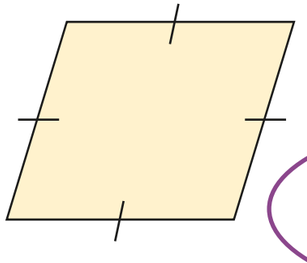

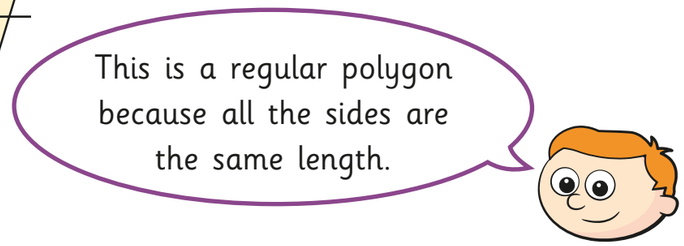

Here is a rhombus.

Do you agree with Ron? No

Explain your answer.

The angles are not all equal.

**6**

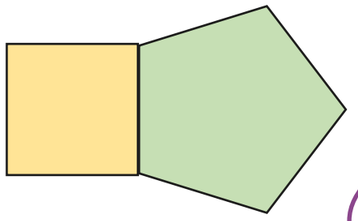

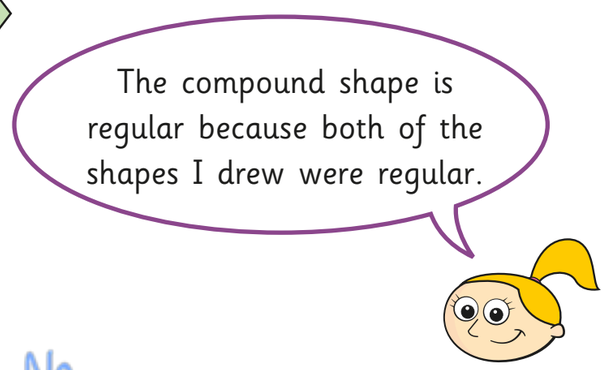

Eva has drawn a square and a regular pentagon.

Do you agree with Eva? No

Explain your answer.

© White Rose Maths 2020