Multiply up to a 4-digit number by a 2-digit number

1

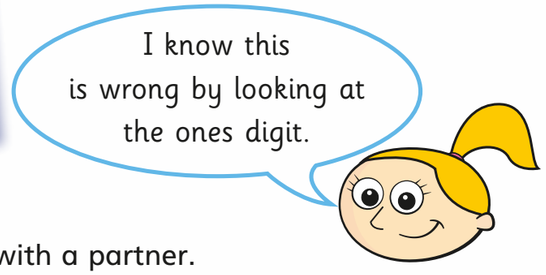

3,257 x 4 = 13,024

Is Eva correct? Talk about it with a partner.

2 Complete the multiplications.

a)

	1	2	3	5	
×			5	3	
	3	7	0	5	
+ 6	1	7	5	0	
6	5	4	5	5	

b)

	4	0	3	6	
×			2	4	
1	6	1	4	4	
+ 8	0	7	2	0	
9	6	8	6	4	

c)

	6	9	7	8	
×			7	6	
4	1	8	6	8	
+ 4	8	8	4	6	0
5	3	0	3	2	8

3 Write the correct multiplications to complete the calculations.

1,247 × 37 **2,031 × 29** **2,413 × 23**

	2	4	1	3	
×			2	3	
	7	2	3	9	
+ 4	8	2	6	0	
5	5	4	9	9	

	1	2	4	7	
×			3	7	
	8	7	2	9	
+ 3	7	4	1	0	
4	6	1	3	9	

	2	0	3	1	
×			2	9	
1	8	2	7	9	
+ 4	0	6	2	0	
5	8	8	9	9	

4 A car park has 230 rows of 17 spaces.

There are 1,250 cars already parked.

How many empty spaces are there?

	2	3	0				3	9	1	0										
×	1	7				-	1	2	5	0										
1	6	1	0				2	6	6	0										
2	3	0	0																	
3	9	1	0																	
																	2,660			

5

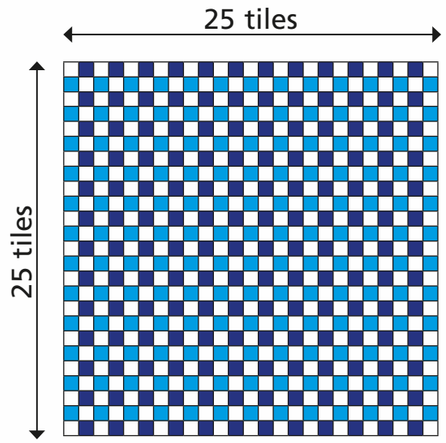

Mr Smith has tiled his kitchen floor.

Each tile costs 18p.

How much does the floor cost in total?

25 × 25 = 625

	6	2	5
×	1	8	
5	0	0	0
+ 6	2	5	0
1	1	2	5

11250p

£112·50

© White Rose Maths 2019

6

1	2	3	6	5

What is the greatest product you can make that is also an odd number?

```
   621
 × 53
 ----
  1863
 31050
 -----
 32913
```

32,913

7 Rosie does 37 sit-ups every day for a year.

Annie does 370 sit-ups every day in July.

Who does more sit-ups and by how many?

365 × 37 = 13505

370 × 31 = 11470

13505 − 11470 = 2035

Rosie does more sit-ups.

She does 2,035 more sit-ups.

8 This is an activity for two players. You will need two different coloured pens or pencils – one for each player.

A	B	C	D	E	F	G	H	I	J

0 Various answers. 100,000

Use any 5 different digits to complete the multiplication.

☐☐☐ × ☐☐ = ☐

Which letter interval does your answer lie in?

Shade the section on the track above.

Take it in turns with a partner to repeat the steps above.

The winner is the first person to shade 3 sections in a row.

☐☐☐ × ☐☐ = ☐

☐☐☐ × ☐☐ = ☐

☐☐☐ × ☐☐ = ☐

☐☐☐ × ☐☐ = ☐

☐☐☐ × ☐☐ = ☐

☐☐☐ × ☐☐ = ☐

☐☐☐ × ☐☐ = ☐

☐☐☐ × ☐☐ = ☐

© White Rose Maths 2019