Circles

1

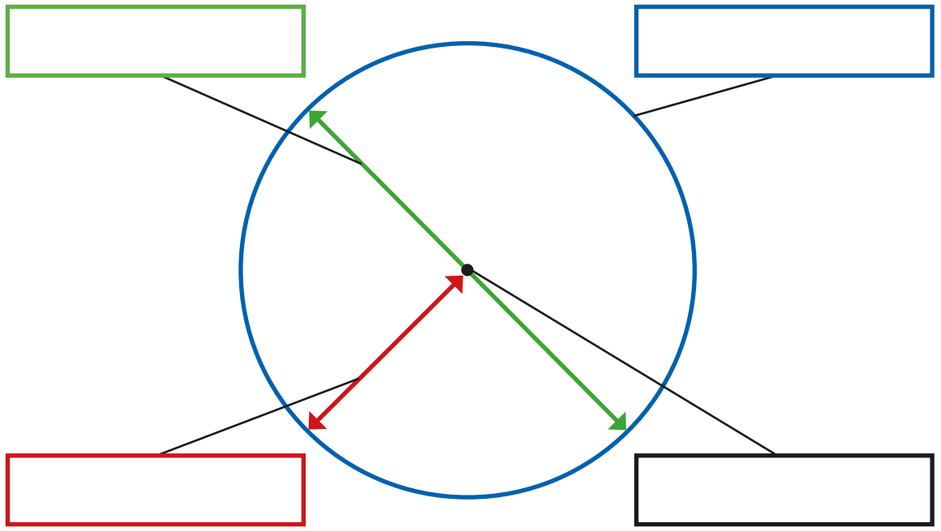

Use the words to label the parts of the circle.

radius | diameter | circumference | centre

2

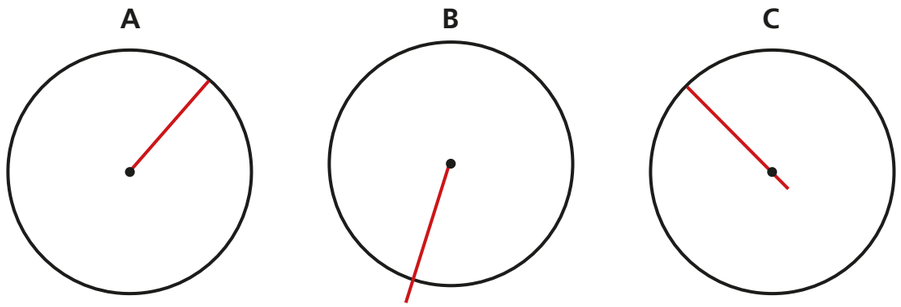

The radius has been marked on each circle.

Is the statement true or false? _____

Explain your answer.

3

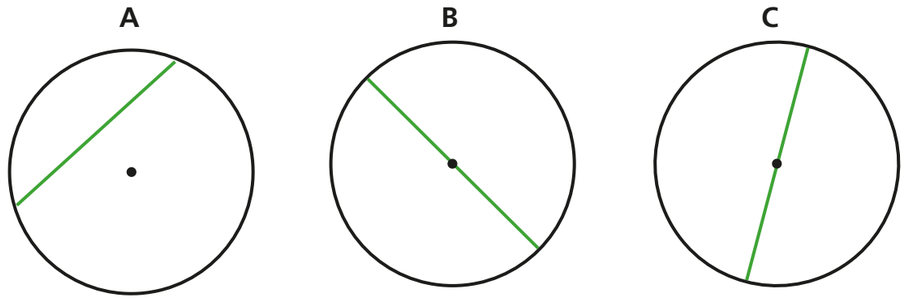

The diameter has been marked on each circle.

Is the statement true or false? _____

Explain your answer.

4

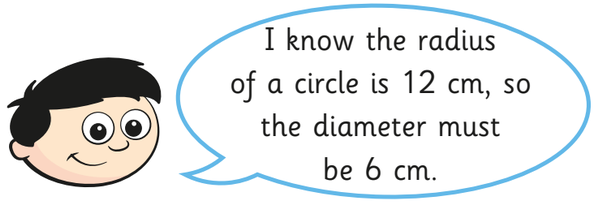

Do you agree with Dexter? _____

Explain your answer.

_____

_____

5 Complete the table.

Radius	Diameter
4 cm	
	12 m
	9 mm
3.5 km	
	12.6 cm

© White Rose Maths 2020

6

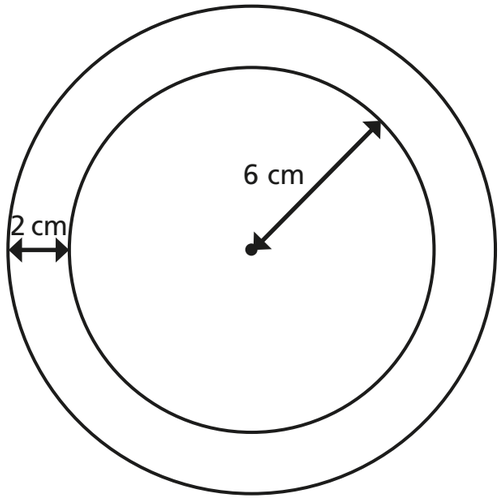

The two circles have the same centre.

Complete the sentences.

The radius of the inner circle is ☐

The diameter of the inner circle is ☐

The radius of the outer circle is ☐

The diameter of the outer circle is ☐

7

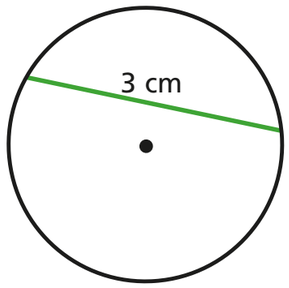

Annie thinks she has accurately measured and labelled the diameter of the circle.

a) Is Annie correct? _____

Explain your answer.

_____

_____

b) Is the diameter greater or less than 3 cm?

Explain how you know to a partner.

8

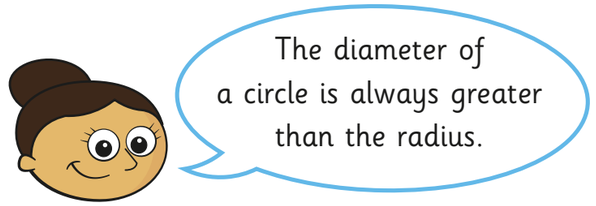

Is Dora correct? _____

Explain your answer.

_____

_____

9

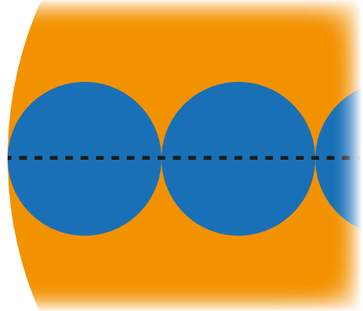

Filip has a large circle with a diameter of 20 cm.

He also has several smaller circles with a radius of 2 cm.

He places the small circles along the diameter of the larger circle as shown.

How many small circles will fit across the larger circle?

☐ small circles

© White Rose Maths 2020