Measure length

1 What is the length of each line?

a)

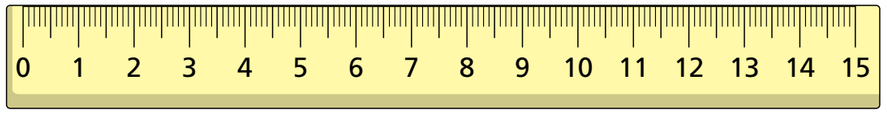

☐ cm

b)

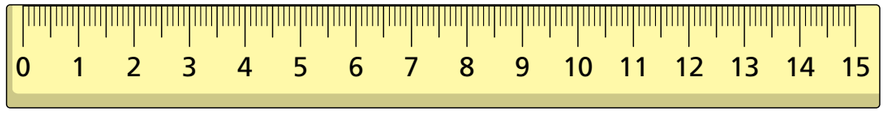

☐ cm

c)

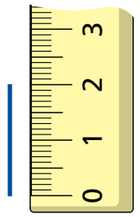

☐ cm

2 Write the length of each line to the nearest millimetre.

a)

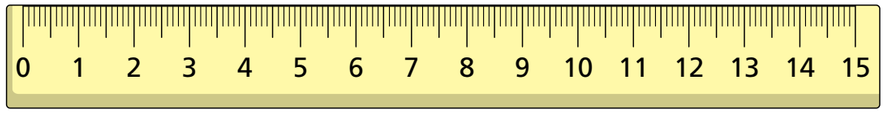

☐ mm

b)

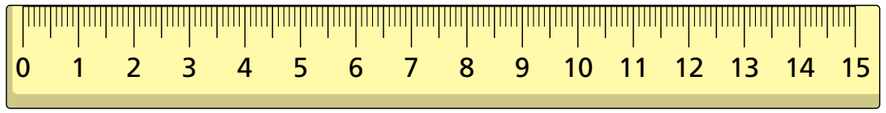

☐ mm

c)

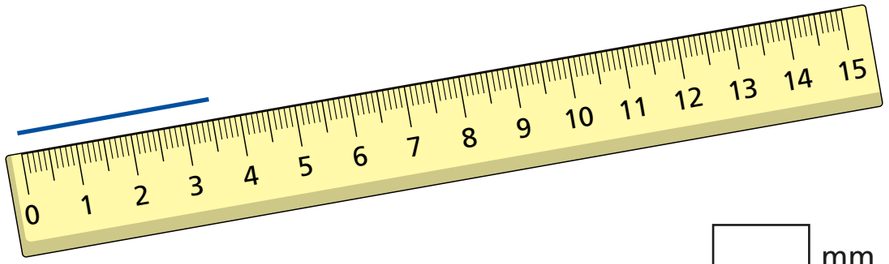

☐ mm

3 Use a ruler to draw lines of these lengths.

a) 5 cm

b) 75 mm

c) 42 mm

© White Rose Maths 2019

4

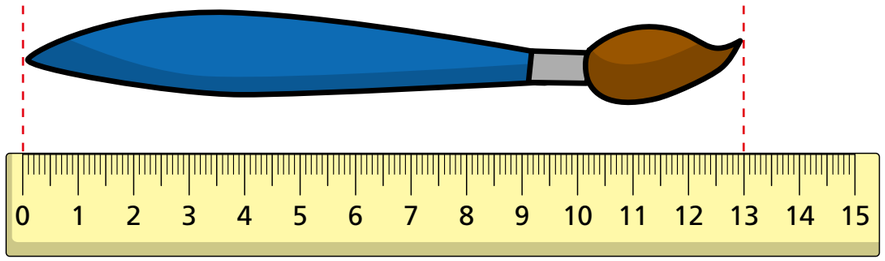

How long is the paintbrush?

The paintbrush is ☐ cm long.

5

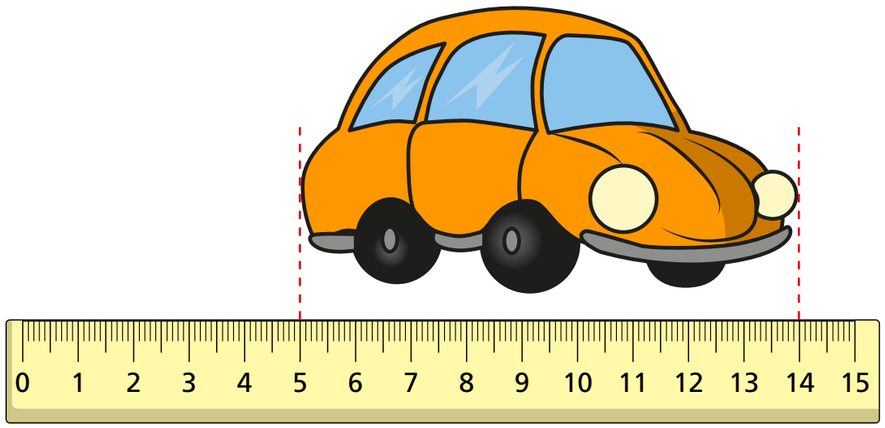

How long is the toy car?

The toy car is ☐ cm long.

6

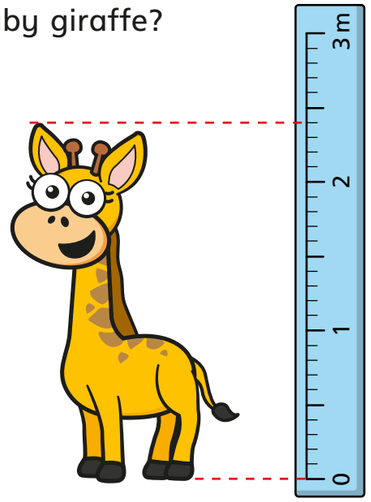

How tall is the baby giraffe?

The baby giraffe is ☐ m and ☐ cm tall.

7 Tick the most sensible estimate for the height of a classroom door.

20 cm	2 m	20 m
☐	☐	☐

8 Find items in the classroom that are the following lengths.

Write your answers in the table.

Less than 10 cm long	Between 10 cm and 1 m long	More than 1 m tall

Compare with a partner.

© White Rose Maths 2019