Find a rule – two step

1

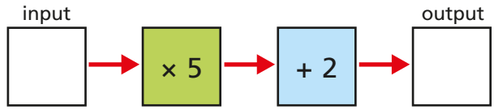

Use the function machine to complete the table.

Input	1	2	3	5	10	50
Output						

2 Here is the same function machine with the steps in the reverse order.

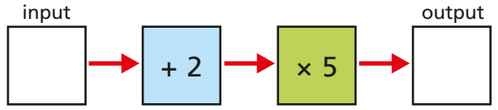

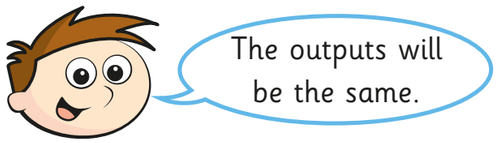

Teddy

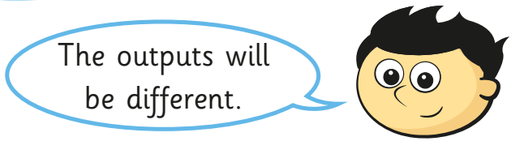

Jack

Explain to a partner who you think is correct.

Use the function machine to complete the table.

Input	1	2	3	5	10	50
Output						

Who is correct? _____

3 Work out the missing outputs and inputs.

a)

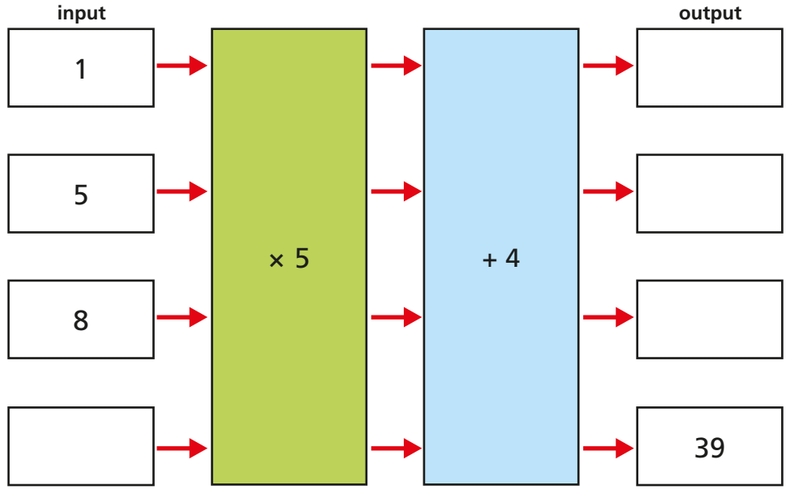

b)

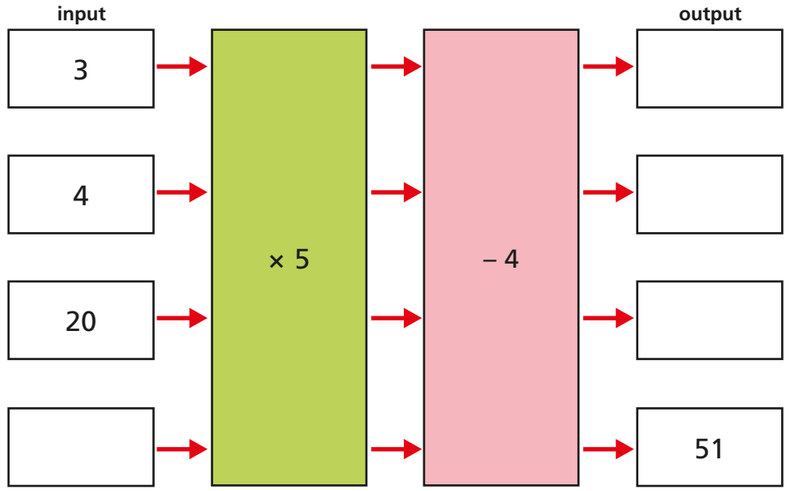

c)

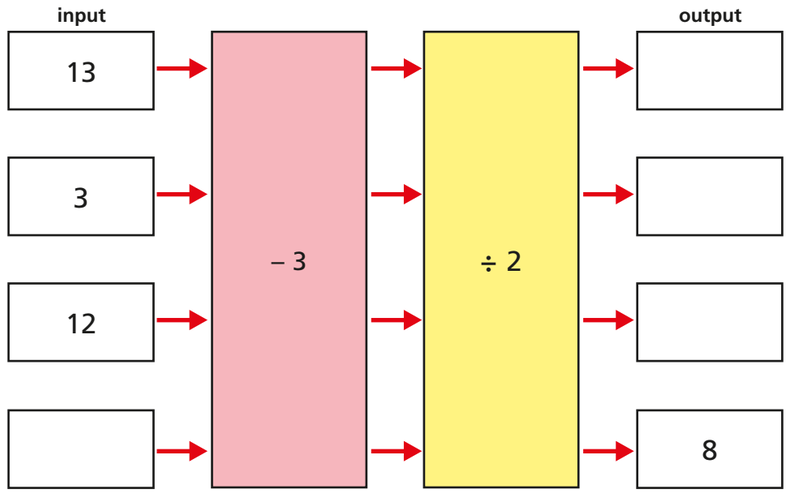

© White Rose Maths 2019

4 Tick the pairs of function machines that will give the same outputs for a given input.

a)

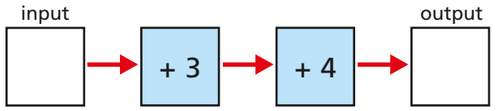

☐

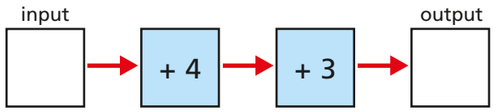

b)

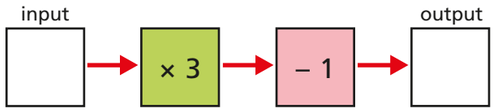

☐

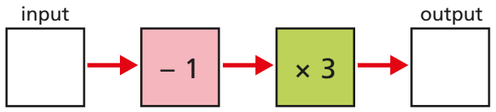

c)

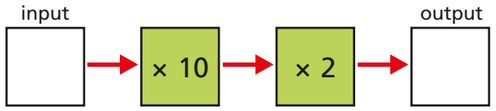

☐

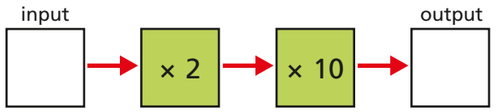

Explain your reasoning to a partner.

5 Here are some 2-step function machines.

For each machine, write a single step that would give the same output.

Check your answers by inputting values.

a)

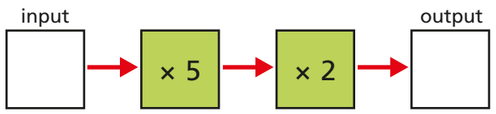

_____

b)

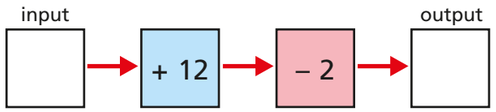

_____

c)

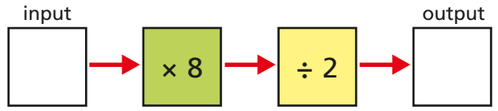

_____

Can all 2-step function machines be written as a 1-step function machine?

Talk about it with a partner.

6

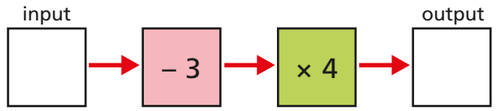

Here is a function machine.

a) Complete the table.

Input	10	3		
Output			40	280

b) Rosie puts a number into the machine and she gets out the same number.

Work out Rosie's number.

☐

7

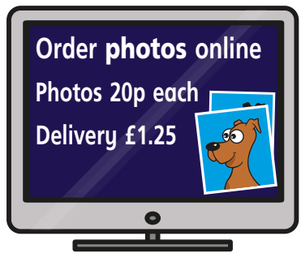

Mr Hall and Mrs Rose order some photos online.

a) Mr Hall orders 16 photos.

How much does he pay?

☐

b) Mrs Rose pays £6.05

How many photos did she order?

☐

© White Rose Maths 2019