Find a half (2)

1

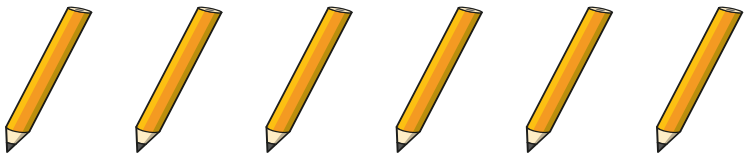

a) Circle half of the pencils.

b) Complete the sentence.

Half of 6 is ☐

2 Colour half of each group.

a)

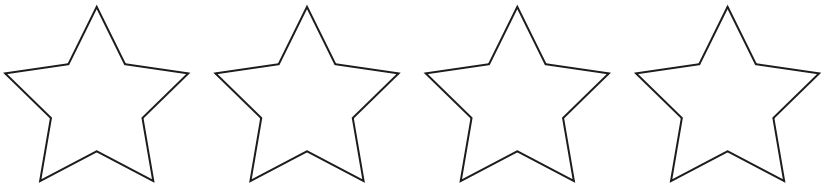

b)

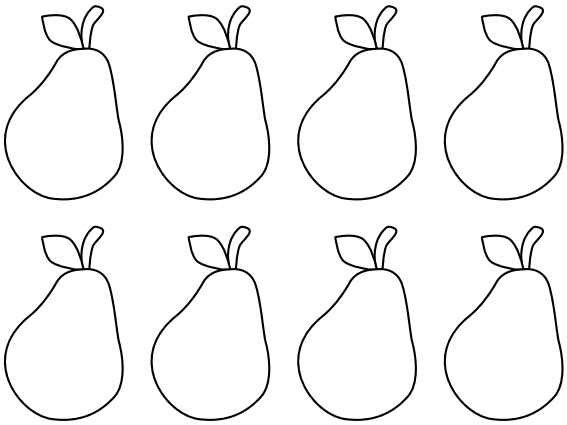

Did you do it the same way as your partner?

3 How many counters are there in each group?

Find half of each group.

a)

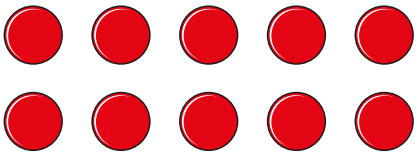

Half of ☐ is ☐

b)

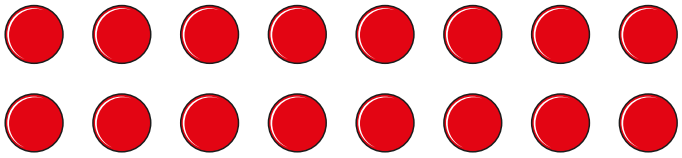

Half of ☐ is ☐

c)

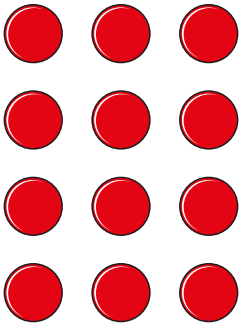

☐ is half of ☐

4 Complete the sentence.

7 is half of ☐

© White Rose Maths 2020