Time to the half hour

1 Match the clocks to the times.

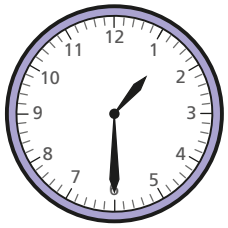

half past 7

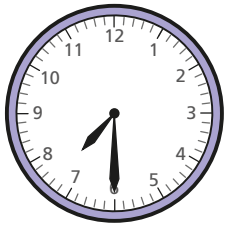

half past 10

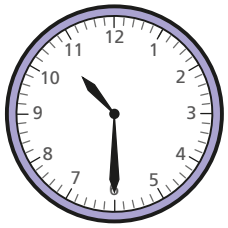

half past 1

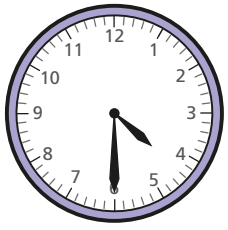

half past 4

2 Match the clocks to the times.

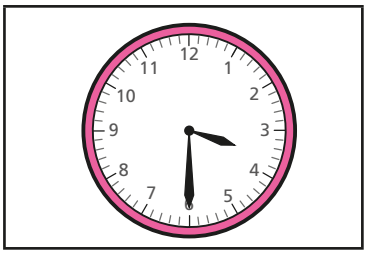

8 o'clock

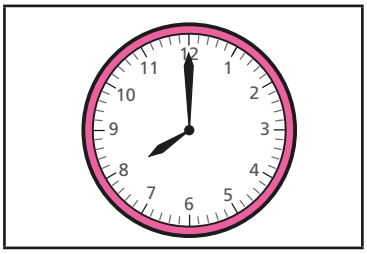

half past 8

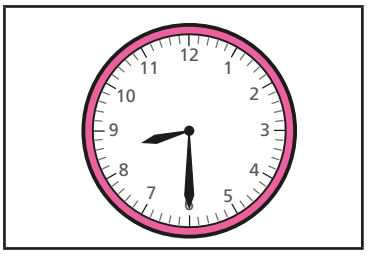

half past 3

3 Tick the time that matches the clock.

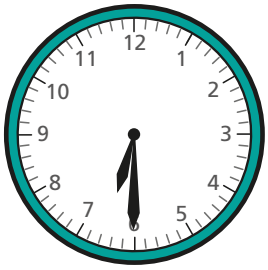

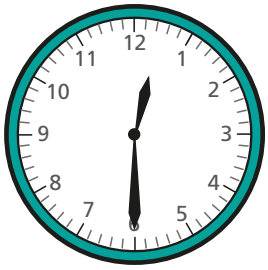

6 o'clock

half past 6

6 o'clock

half past 12

4 Complete the pattern.

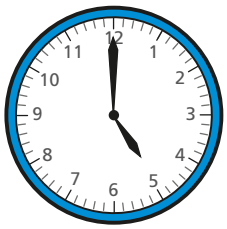

5 o'clock

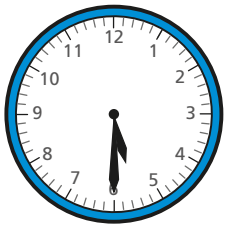

half past _____

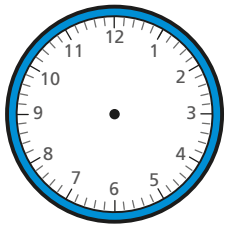

6 o'clock

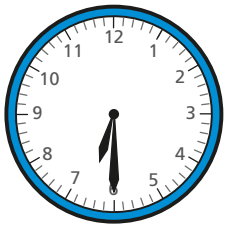

half past _____

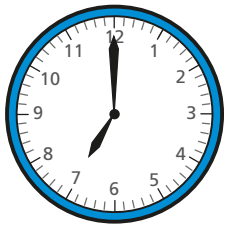

_____ o'clock

What time comes next?

© White Rose Maths 2020