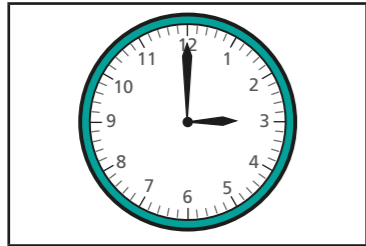



O'clock and half past


1 Match the clocks to the times.



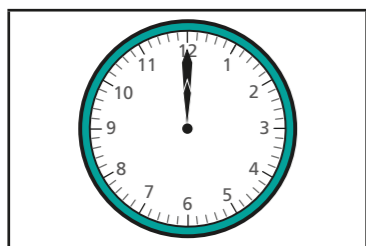
7 o'clock



3 o'clock



12 o'clock

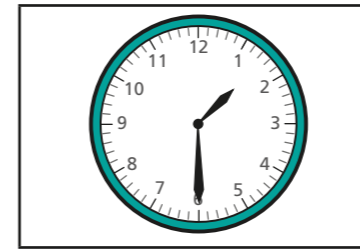


10 o'clock

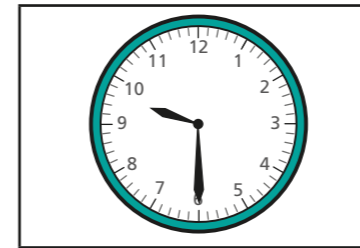
Complete the sentence.

At o'clock, the minute hand points to

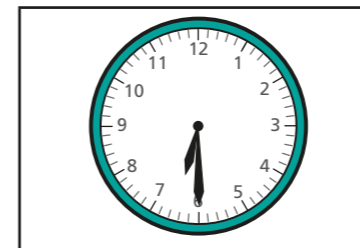
2 Match the clocks to the times.




half past 4



half past 1



half past 9



half past 6




Complete the sentence.

At half past, the minute hand points to

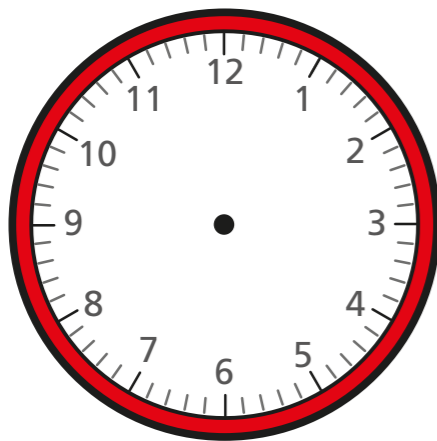
- 3 Write the time shown on each clock.
Use the word bank to help you.

o'clock

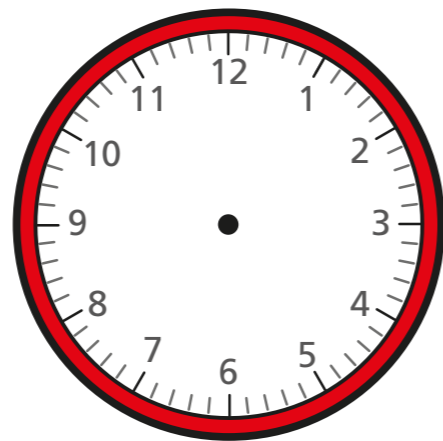
half past



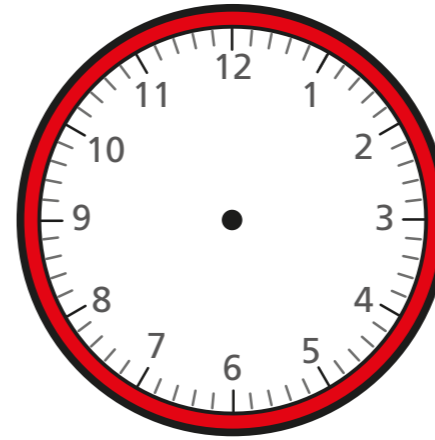
- 4 Draw hands to show the time on each clock.



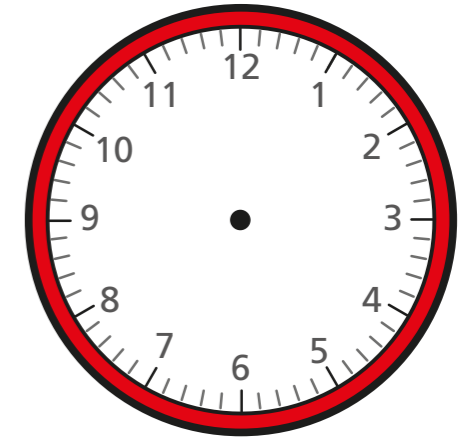
half past 11



half past 3



4 o'clock




1 o'clock

- 5 Circle to show whether each sentence is true or false.

a) The clock shows 6 o'clock.

true


false



b) The clock shows half past 10

true


false



c) The clock shows half past 12

true

false



Compare answers with a partner.

