# Recognise and describe 3D shapes

**1**

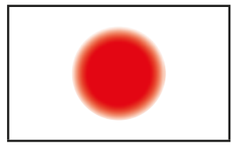

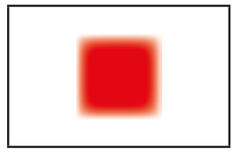

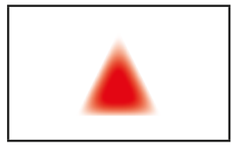

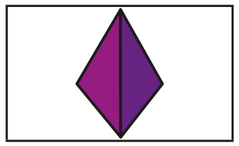

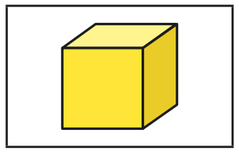

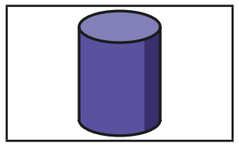

Kim paints the faces of some 3D shapes.

She stamps the faces on to a sheet of paper.

Match the stamp to the 3D shape.

**2**

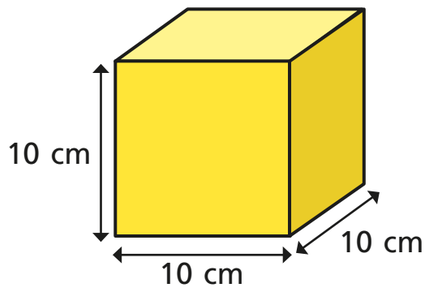

A cube is a special type of cuboid.

What is special about each face of a cube?

Talk about it with a partner.

**3** Which of the shapes is a cube? Tick your answer.

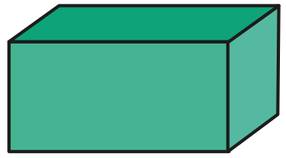

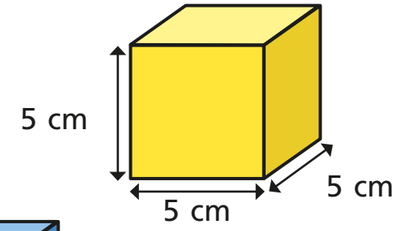


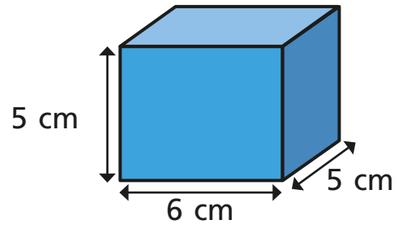


**4**

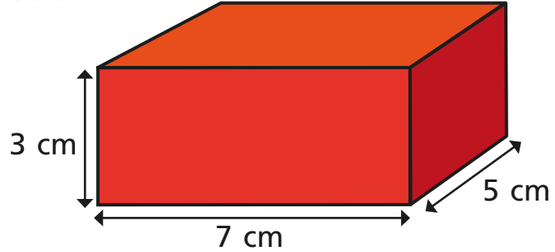

Here is a cuboid.

What do you notice about the opposite faces of a cuboid?

_____

_____

**5**

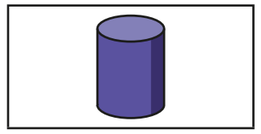

Match the 3D shapes to the labels.

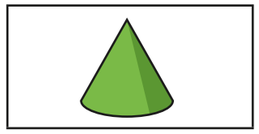

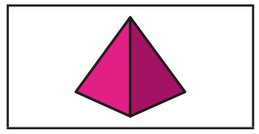

| | | |
|---|---|---|
| square-based pyramid | cylinder | cone |

© White Rose Maths 2020

**6** Here are some shapes.

**a)**

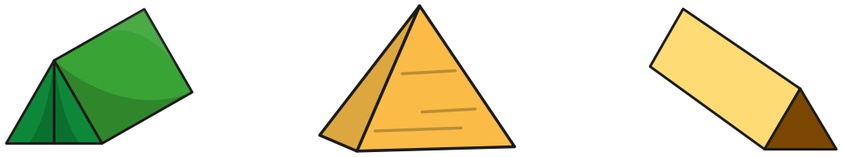

Circle all the triangular prisms.

**b)**

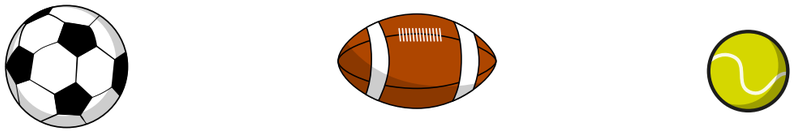

Circle all the spheres.

**7** Complete the table.

| Shape | Number of edges | Number of faces | Number of vertices |
|---|---|---|---|
| 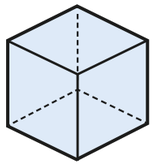 | | | |
| 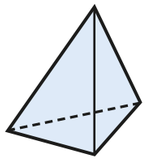 | | | |
| 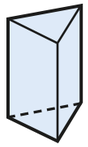 | | | |

**8**

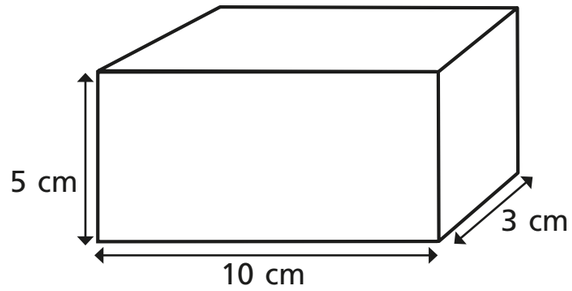

Here is a cuboid.

**a)** Shade a face that is a 5 cm by 3 cm rectangle.

**b)** What are the measurements of one of the other faces?

☐ cm by ☐ cm

**9** Huan sorts some shapes into prisms and non-prisms.

**Prisms**

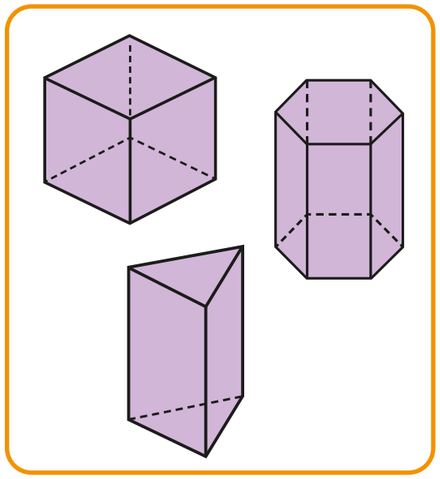

**Non-prisms**

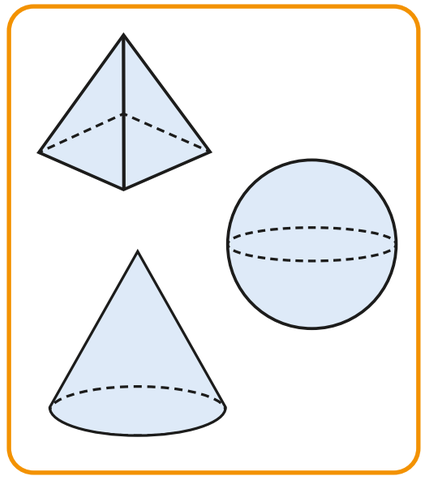

Talk to a partner about what a prism is like.

Can you find any prisms and non-prisms in your classroom?

© White Rose Maths 2020