Quadrilaterals

1 Use the word bank to label each quadrilateral.

rhombus | parallelogram | trapezium | rectangle | square

a)

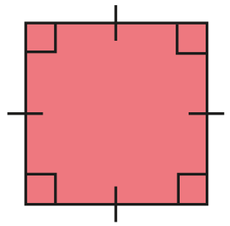

_____

b)

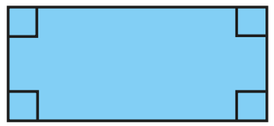

_____

c)

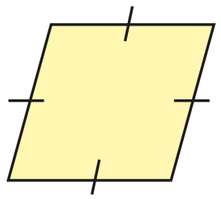

_____

d)

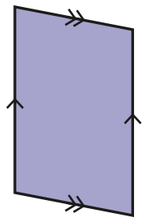

_____

e)

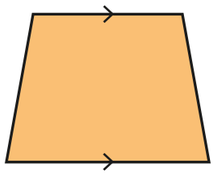

_____

How did you know which shape was which?

2 Here are some quadrilaterals.

A

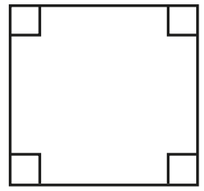

B

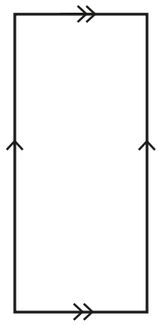

C

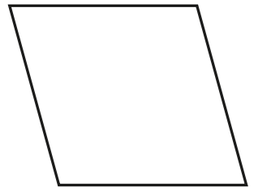

D

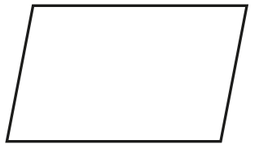

E

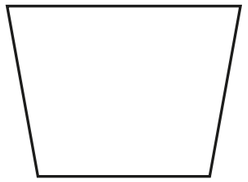

a) Mark any right angles on the shapes.
One shape has been done for you.

b) Mark any pairs of parallel lines.
One shape has been done for you.

c) Which shapes do not have any right angles?

_____

d) Which shapes have two pairs of parallel lines?

_____

e) Which shapes have four equal sides?

_____

Compare answers with a partner.

© White Rose Maths 2020

3 Complete the table.

Shape	Polygon?	Number of sides	Number of right angles	Number of pairs of parallel sides	Number of equal sides
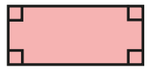	Yes	4	4	2	2 pairs
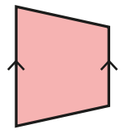					2
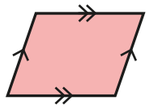					
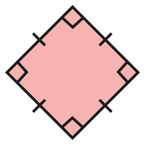					
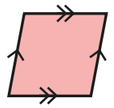					
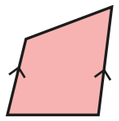					

What is the same about all of the shapes?

What is different?

4

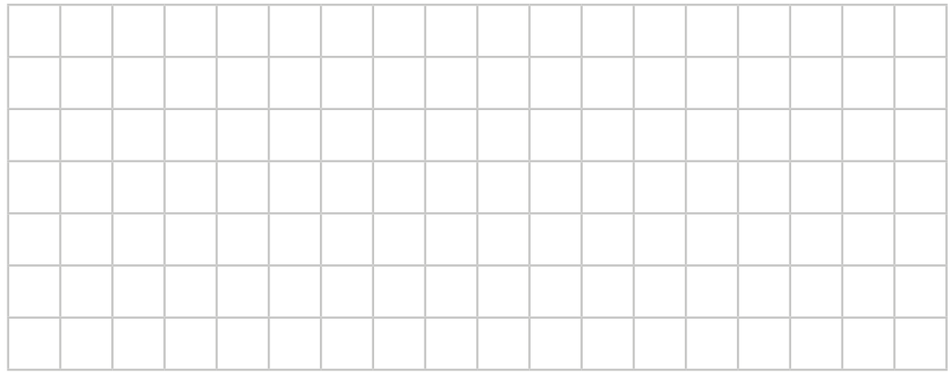

Draw the shapes on the grid.

a) square **b)** trapezium **c)** parallelogram

5

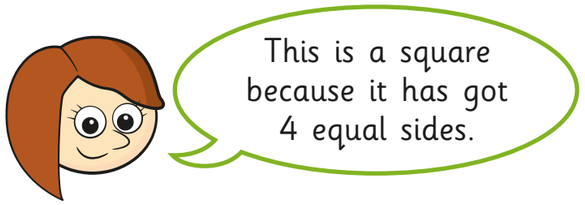

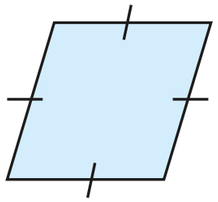

Do you agree with Rosie? _____

Explain your answer.

6 Complete this Frayer Model to describe a quadrilateral.

My definition	Key characteristics
Quadrilateral	
Example	Non-example

© White Rose Maths 2020