Reflection

1 Reflect each shape in the mirror line.

a)
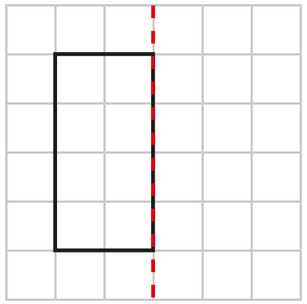

d)
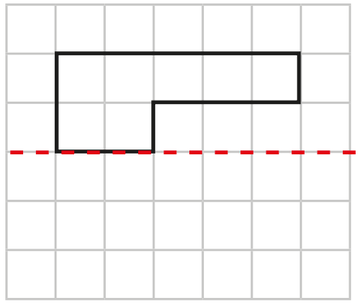

b)
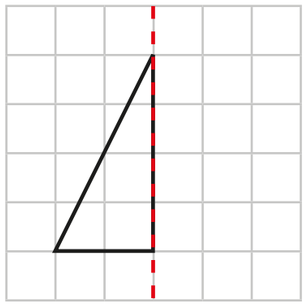

e)
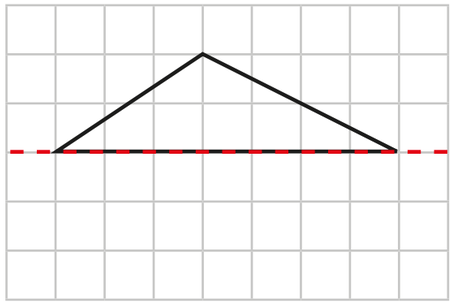

c)
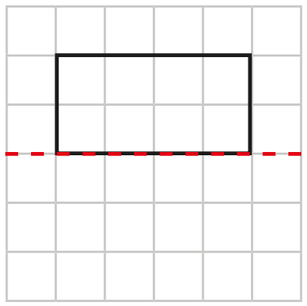

f)
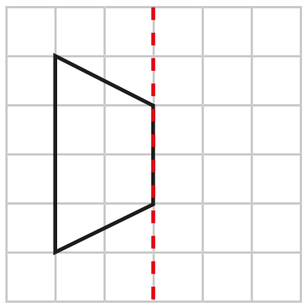

2 Reflect each shape in the mirror line.

a)
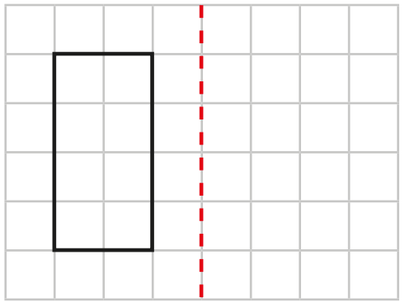

d)
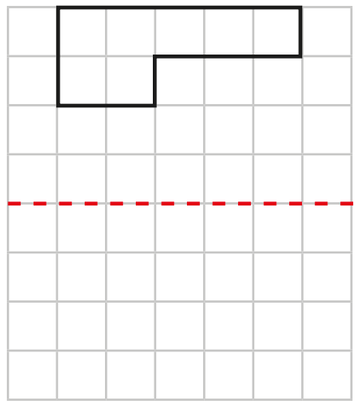

b)
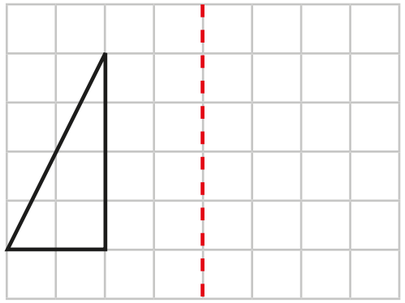

e)
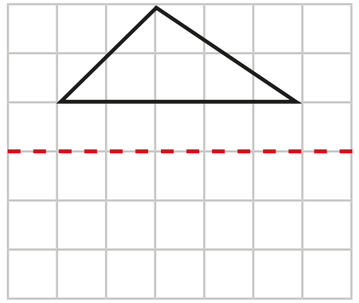

c)
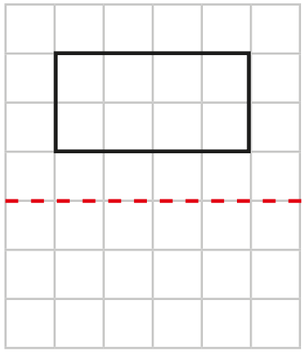

f)
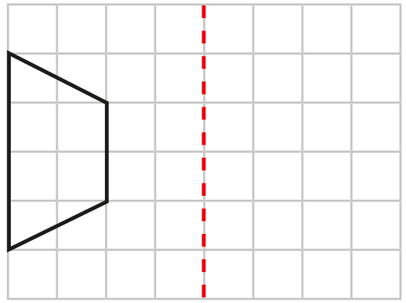

3 Which diagrams show a correct reflection in the given mirror line?

Tick your answers.

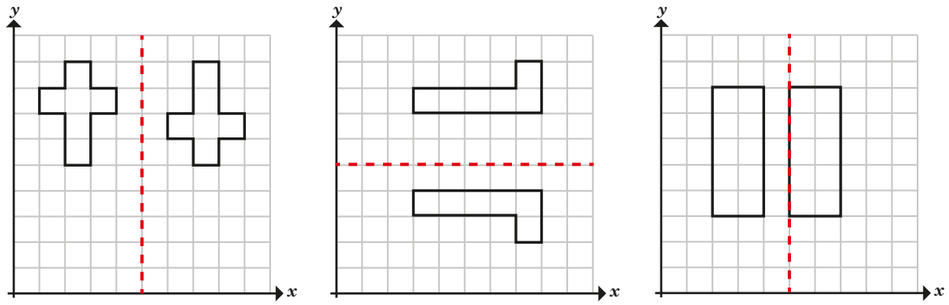

© White Rose Maths 2020

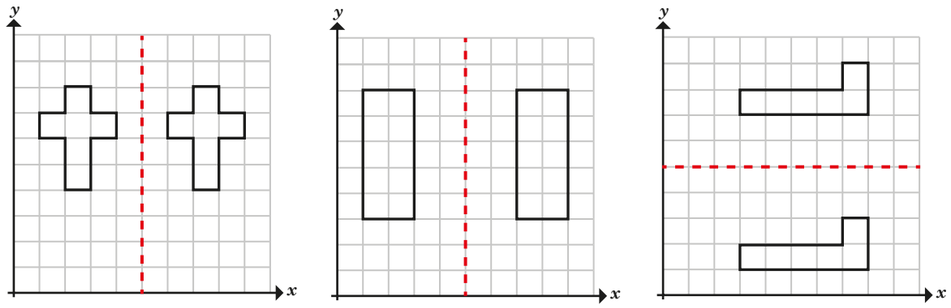

Talk to a partner about the mistakes that have been made.

4 Reflect the objects in the given mirror lines.

a)

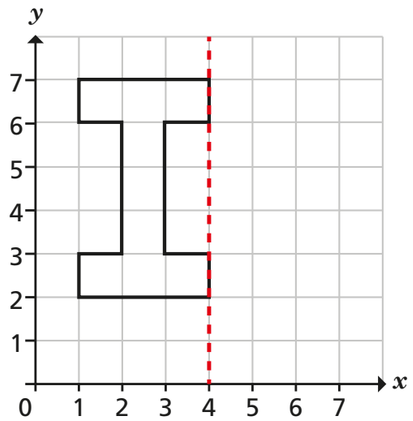

c)

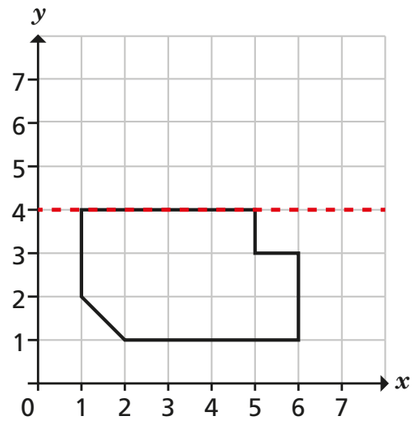

b)

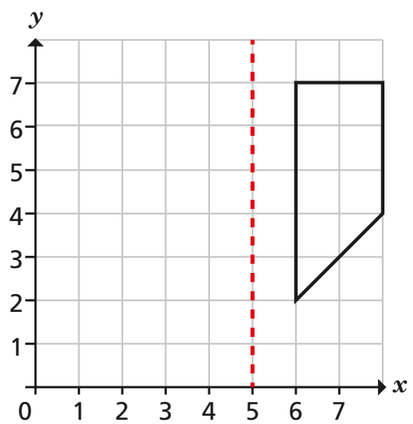

d)

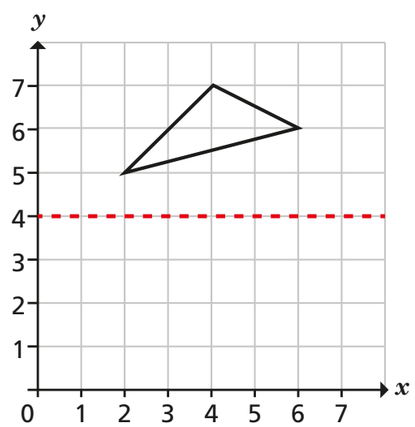

5

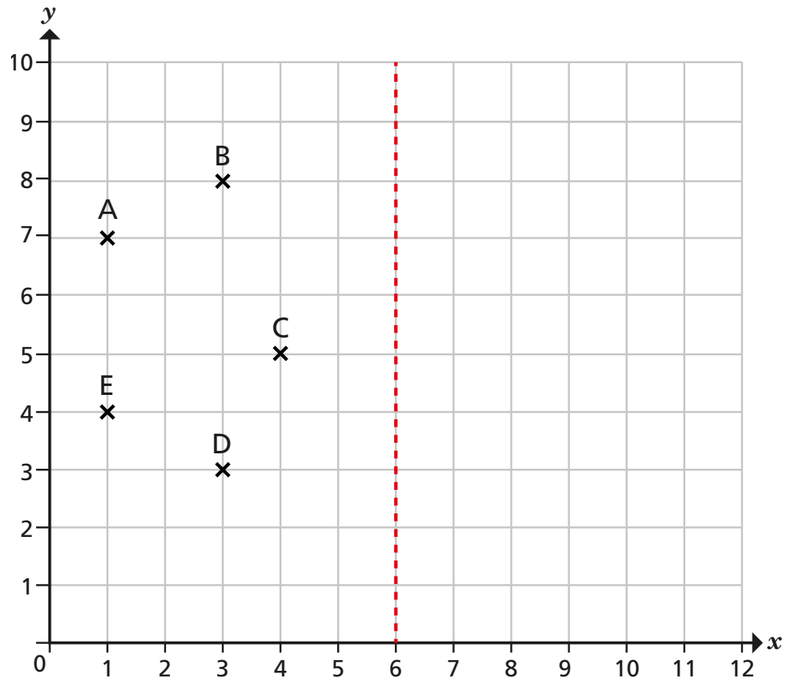

Five points are plotted on a coordinate grid.

a) Join the points to form a polygon. This is the object.

What type of polygon is the object? _____

b) Reflect the object in the given mirror line.

What type of polygon is the image? _____

c) Label the reflected vertices P, Q, R, S and T.

Write the new coordinates.

P (☐ , ☐) Q (☐ , ☐) R (☐ , ☐)

S (☐ , ☐) T (☐ , ☐)

d) The image and the object are identical polygons.

Is this statement true or false? _____

Talk about it with a partner.

© White Rose Maths 2020